Activities between Grades K and 1

Mathseeds

SUMMER

FUN PACK

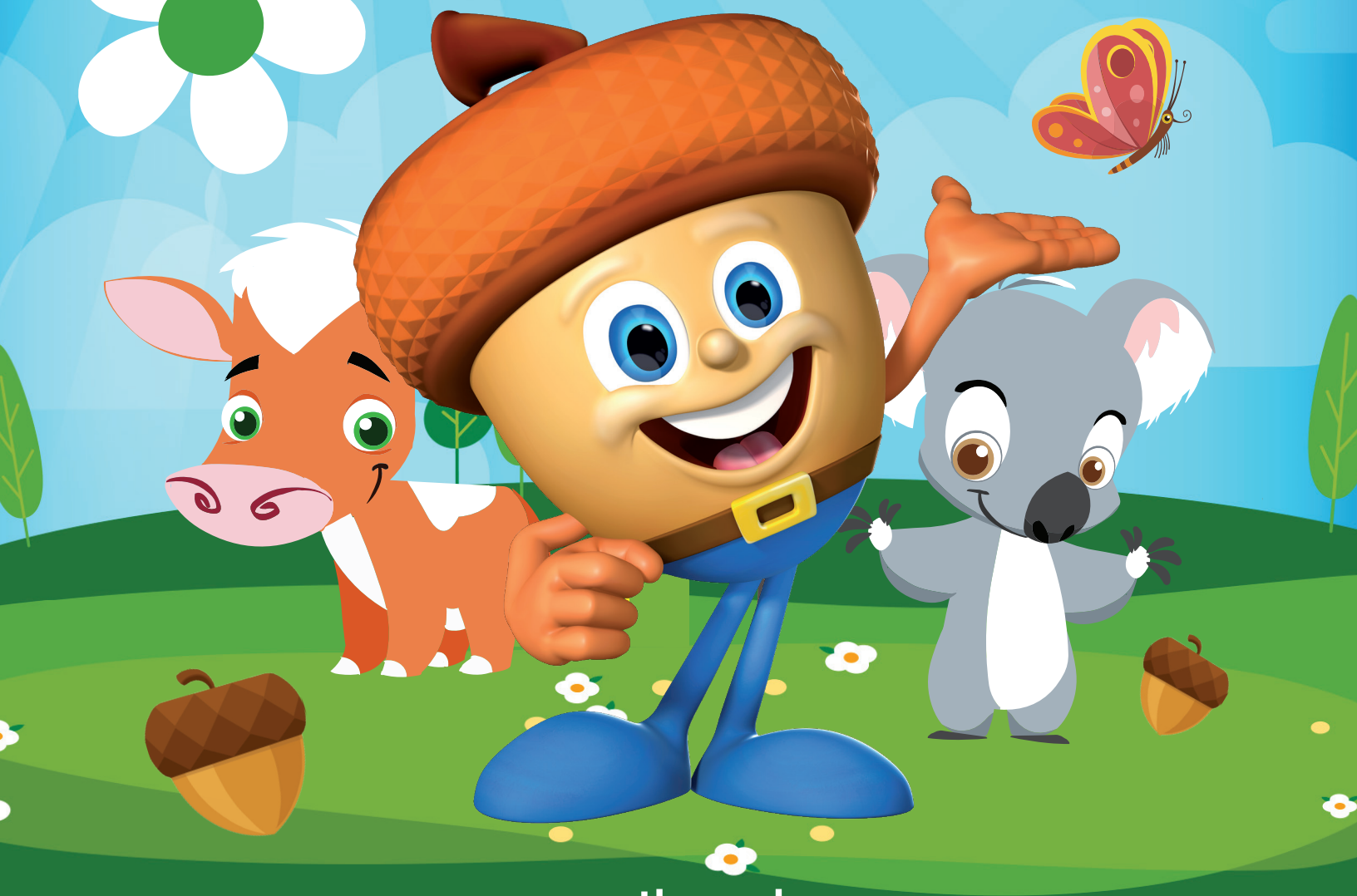

www.mathseeds.com

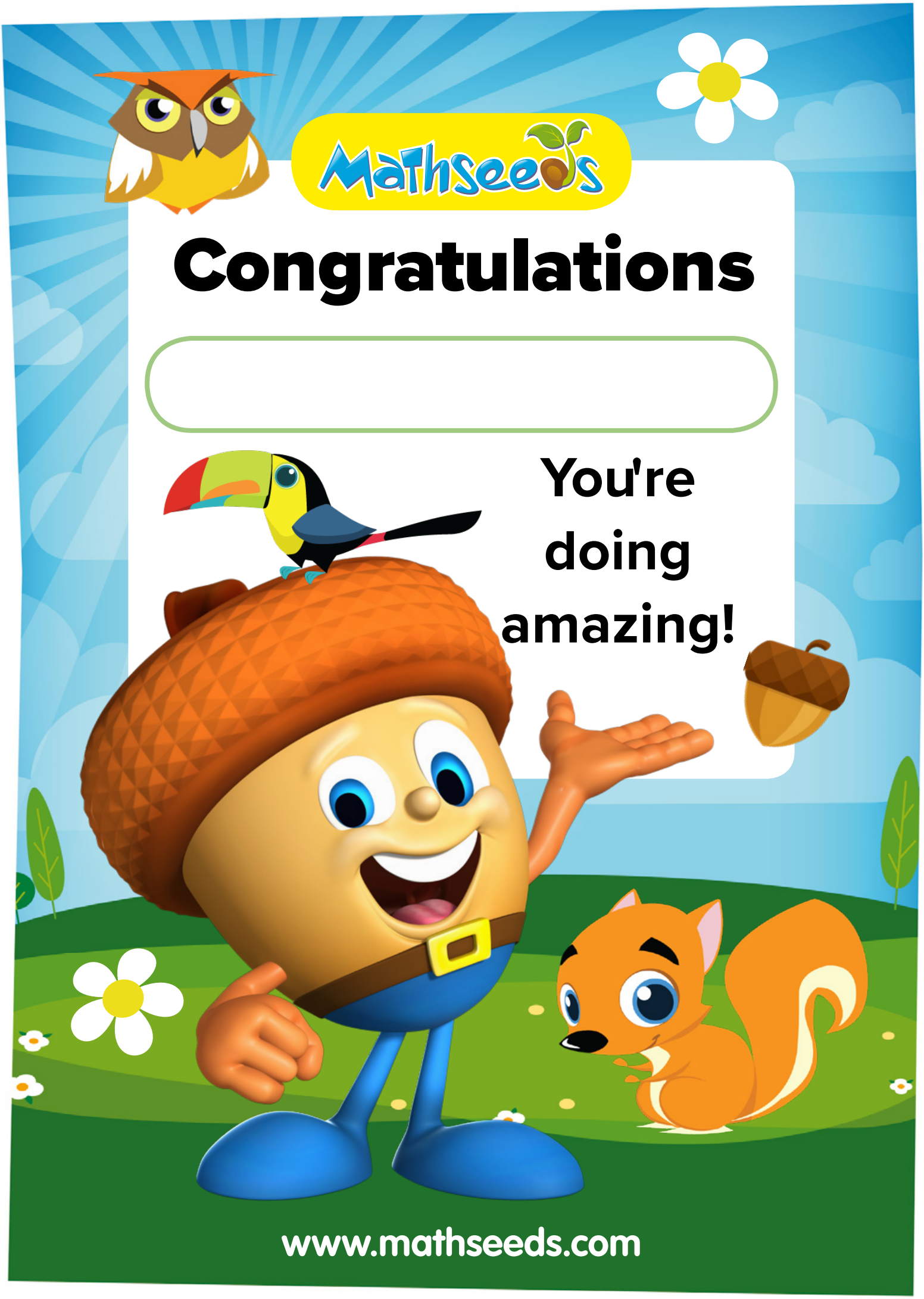
Mathseeds
Congratulations
You're doing amazing!
www.mathseeds.com

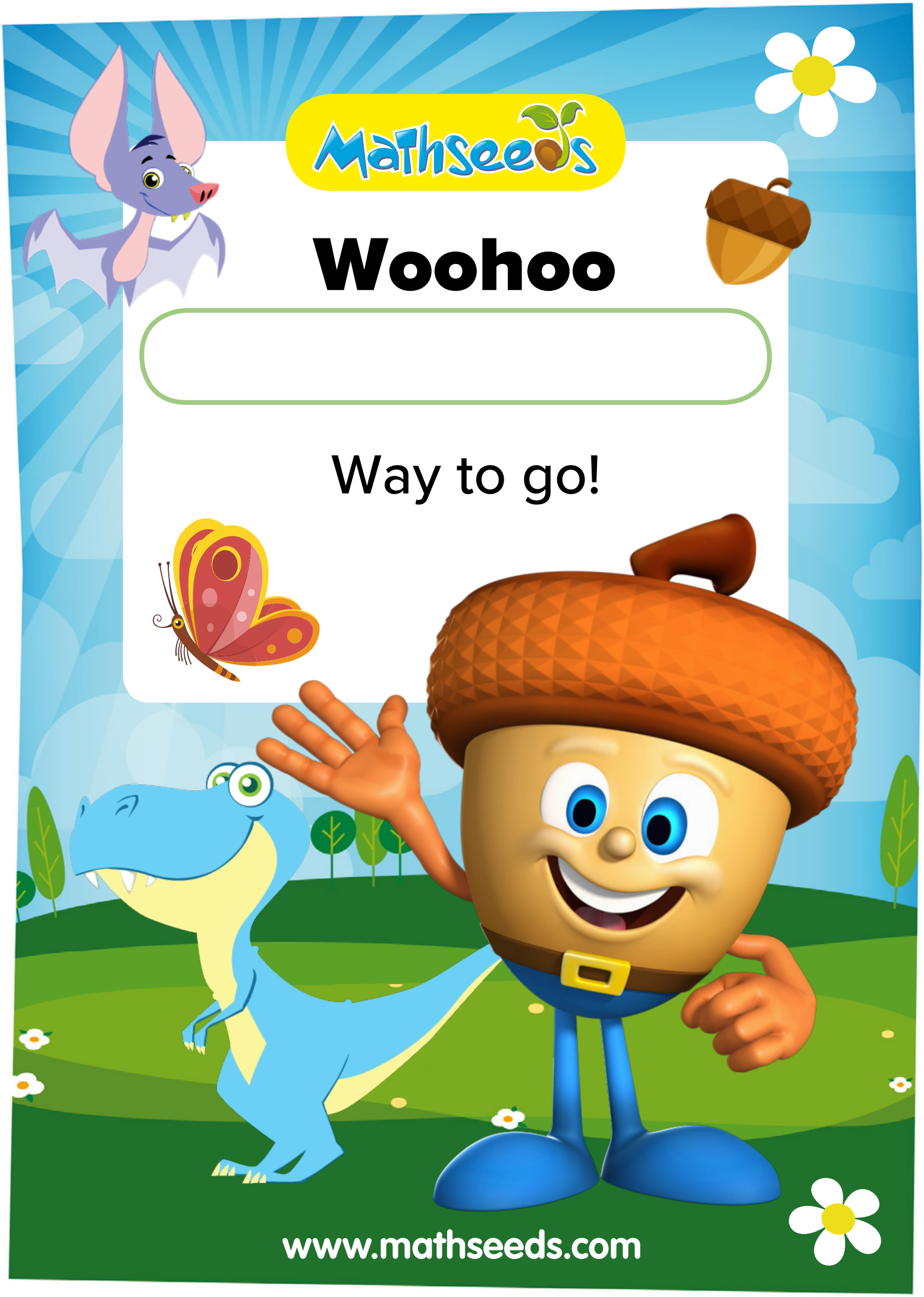
Mathseeds
Woohoo
Way to go!
www.mathseeds.com

Get Ready for Grade 1

Numbers to 10
Online lesson: Lesson 20 – Numbers 1-10
Worksheets: Number Sequence, Counting Items

Counting Back
Online lesson: Lesson 21 – Counting Back from 10
Worksheets: Count and Match, Number Sequence

Compare Numbers
Online lesson: Lesson 22 – More, Less, the Same
Worksheets: More and Less, The Same

2D Shape Attributes
Online lesson: Lesson 23 – 2D Shapes
Worksheets: Curved and Straight, Shape Sides

Add to 5
Online lesson: Lesson 24 – Adding to 5
Worksheets: Count to Add, Draw and Add

Bonus

Poster: Greater Than, Less Than
Online: Driving Tests Early Number 1-8 and Early Geometry 1-14
Sheets: Pick a Number, Doc's Shapes, Word Problems 1
Game: Pitstop Addition

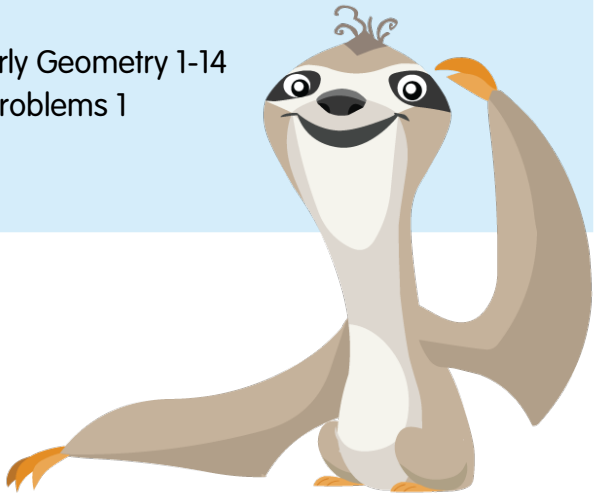

Mathseeds © Blake eLearning

Greater Than, Less Than

There are **more** apples **than** oranges.

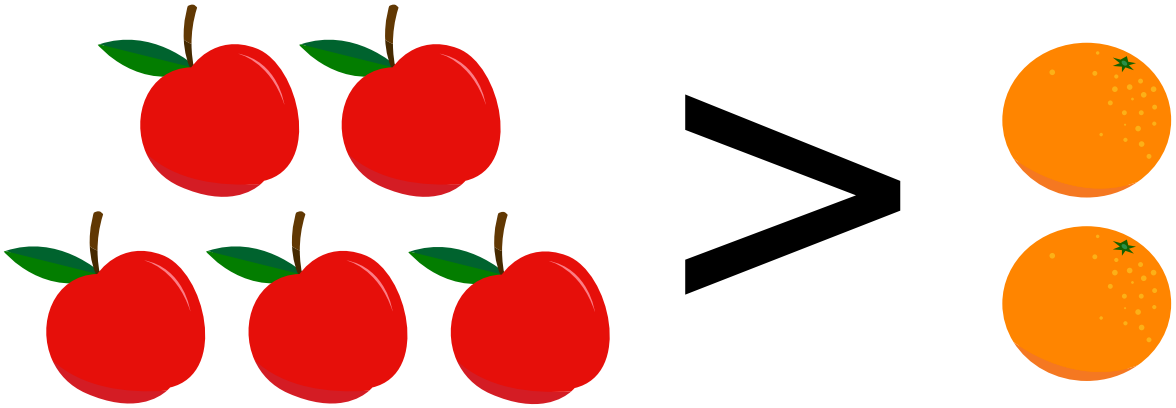

There are **less** flowers **than** stars.

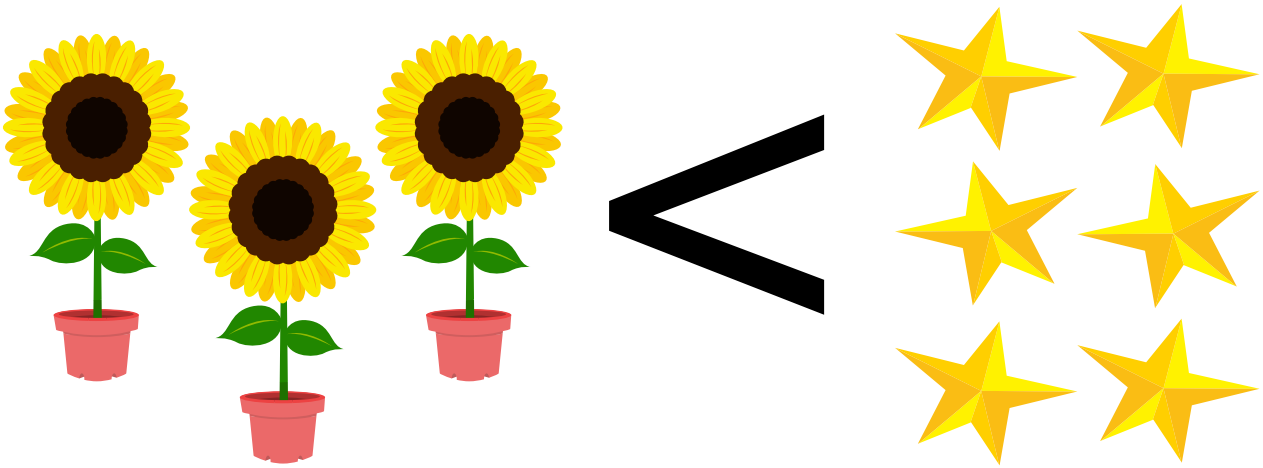

$10 > 5$

10 is **greater than** 5.

$4 < 8$

4 is **greater than** 8.

Mathseeds © Blake eLearning

1

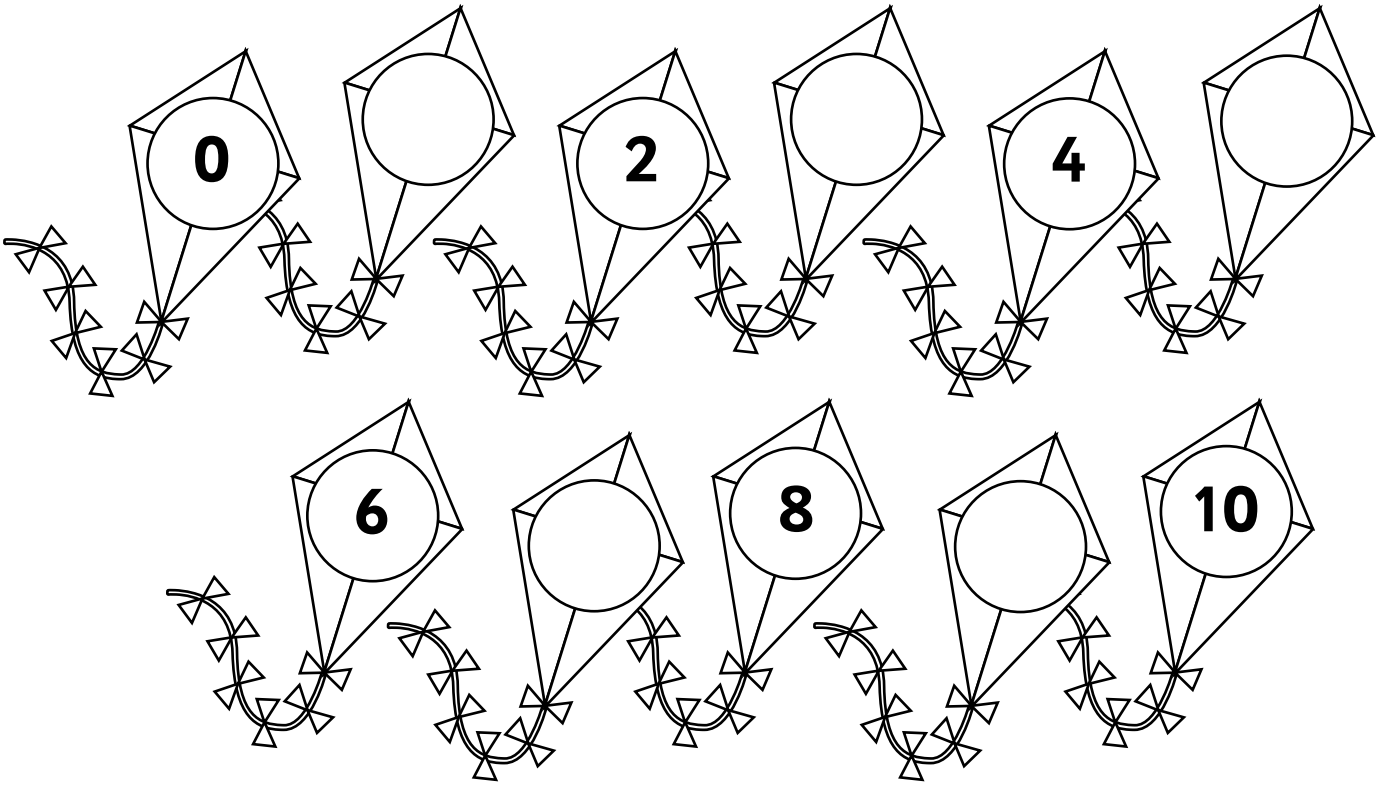

Write the missing numbers. Color the kites.

2

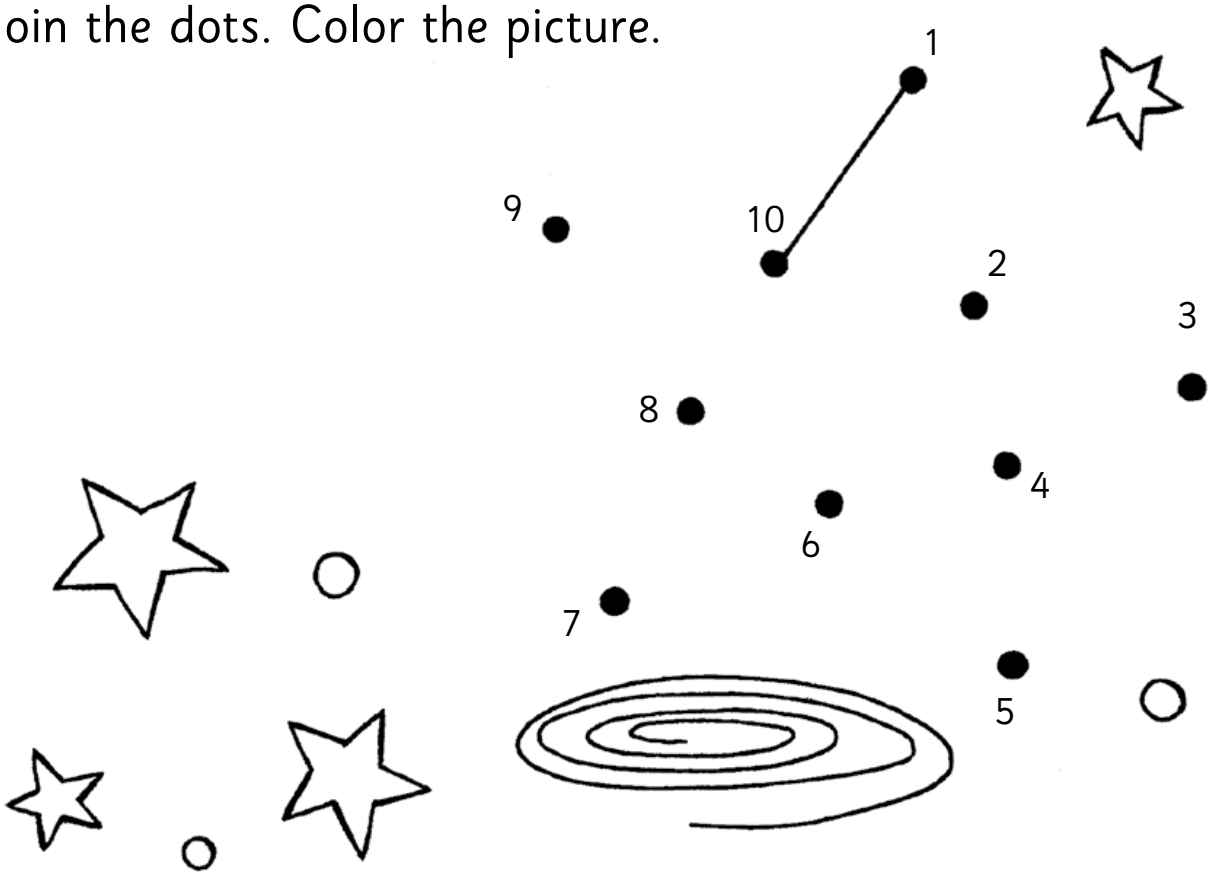

Join the dots. Color the picture.

Mathseeds © Blake eLearning

1

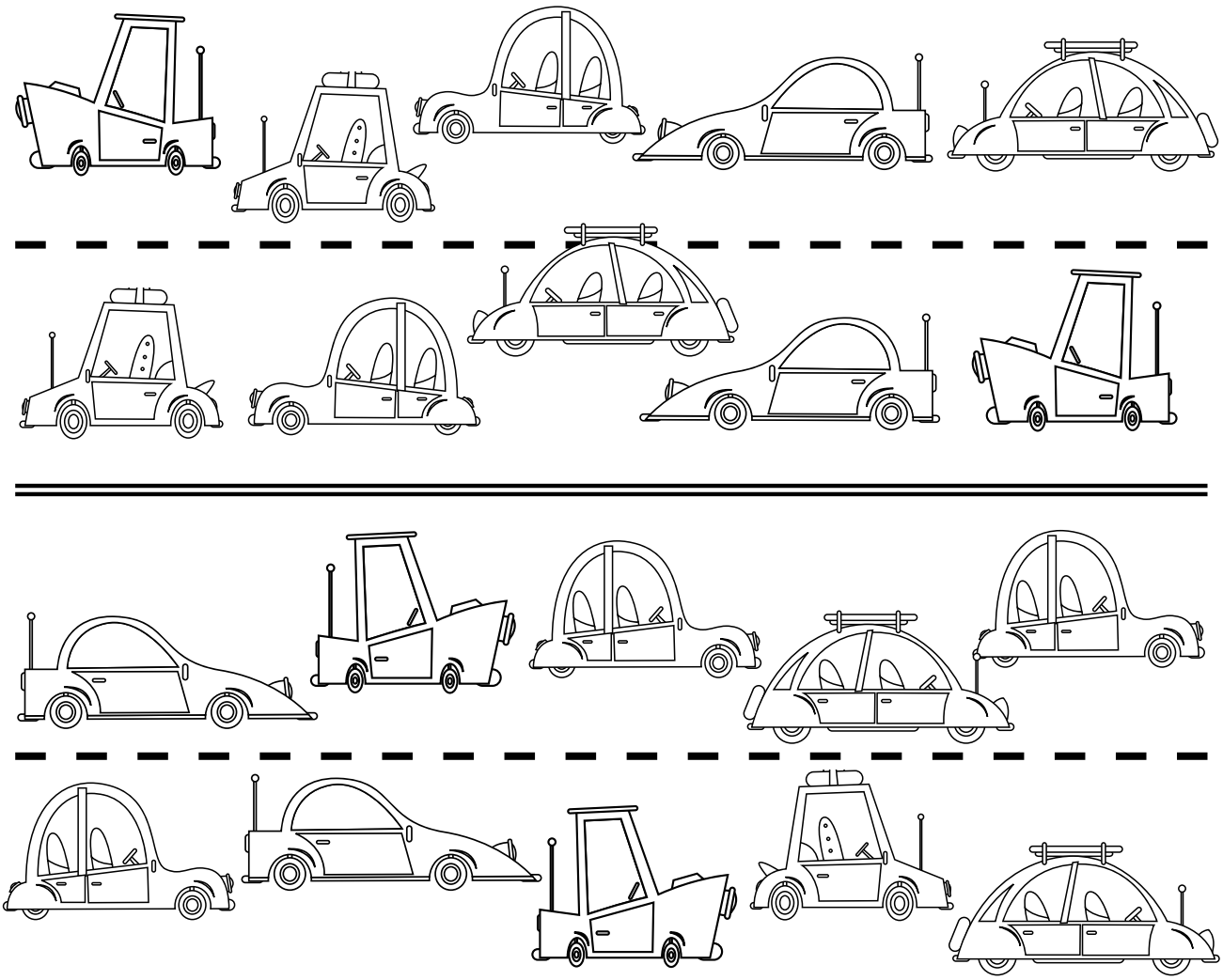

Color the cars. 10 = red, 6 = blue, 3 = yellow and 1 = green.

2 Draw 7 purple cars and 5 black cars.

Mathseeds © Blake eLearning

COUNT AND MATCH

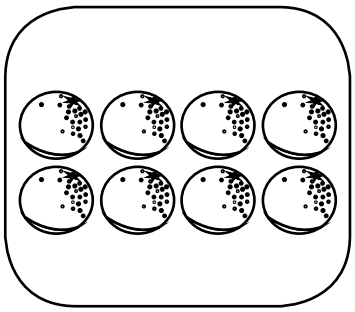

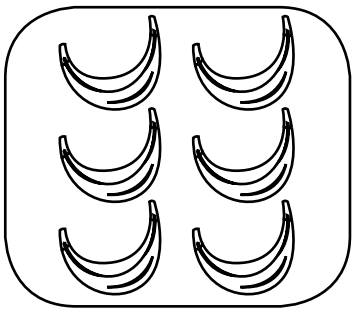

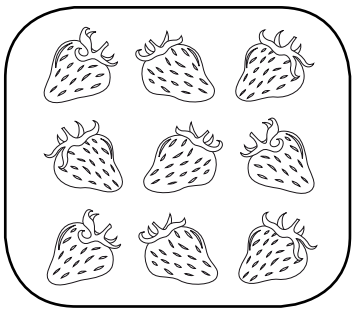

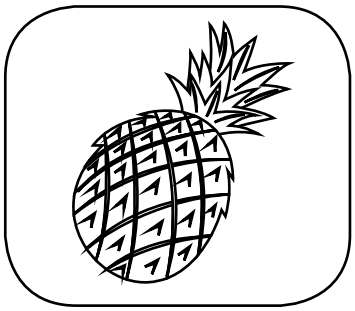

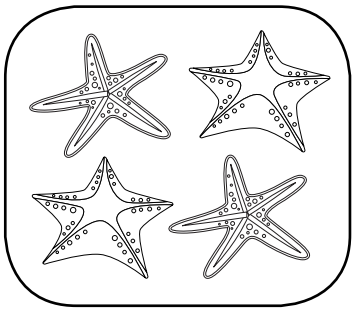

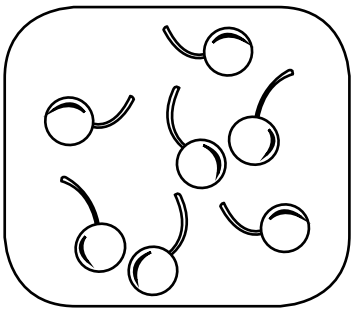

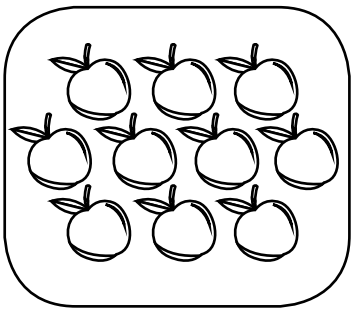

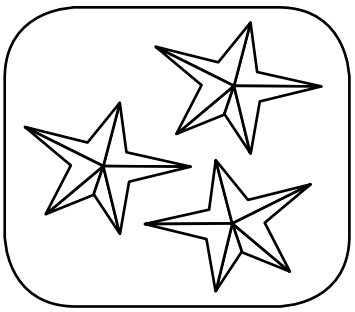

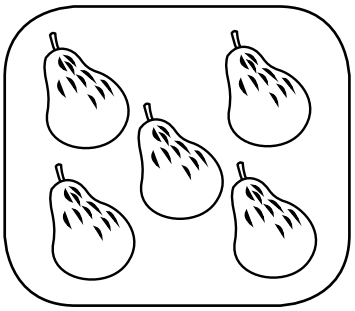

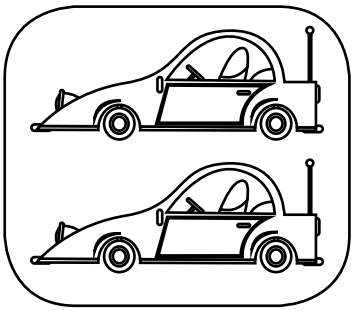

Write the missing numbers. Match to the pictures.

10

9

4

1

Mathseeds © Blake eLearning

1

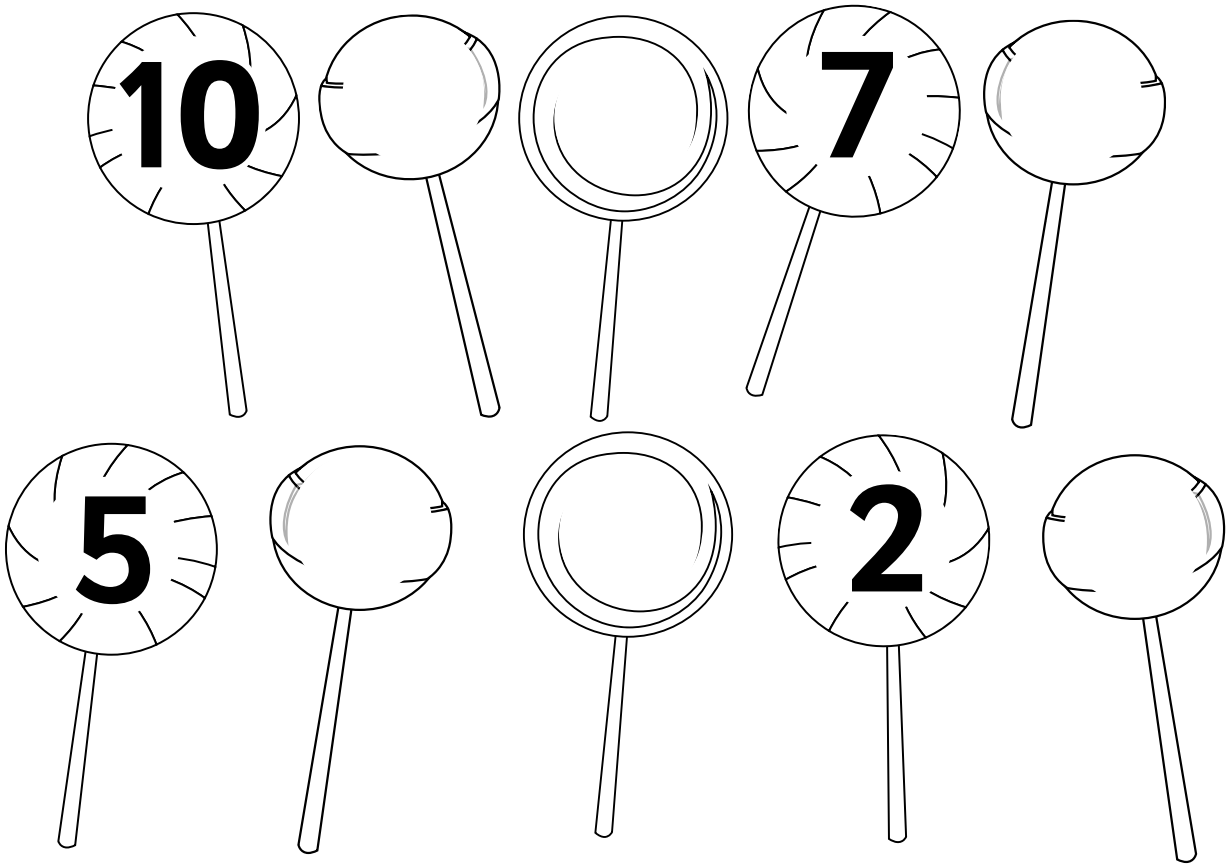

Write the missing numbers.

2

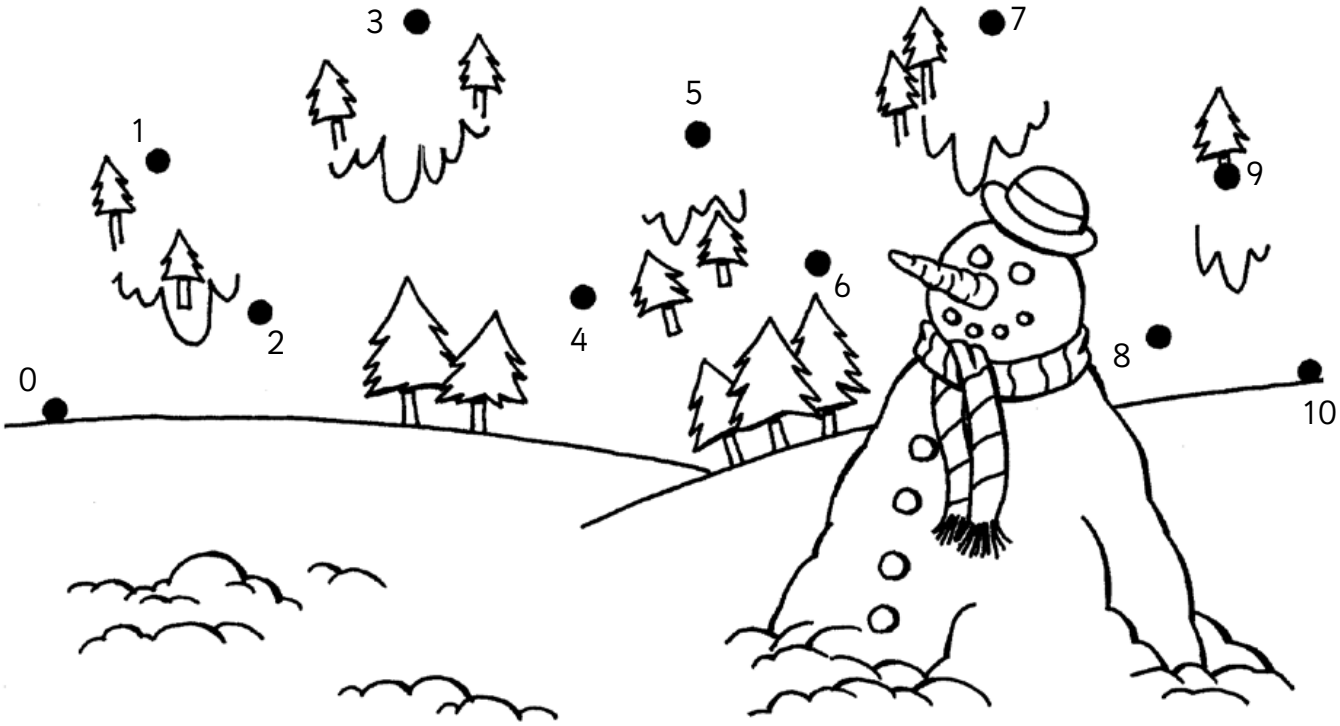

Join the dots.

Mathseeds © Blake eLearning

MORE AND LESS

1

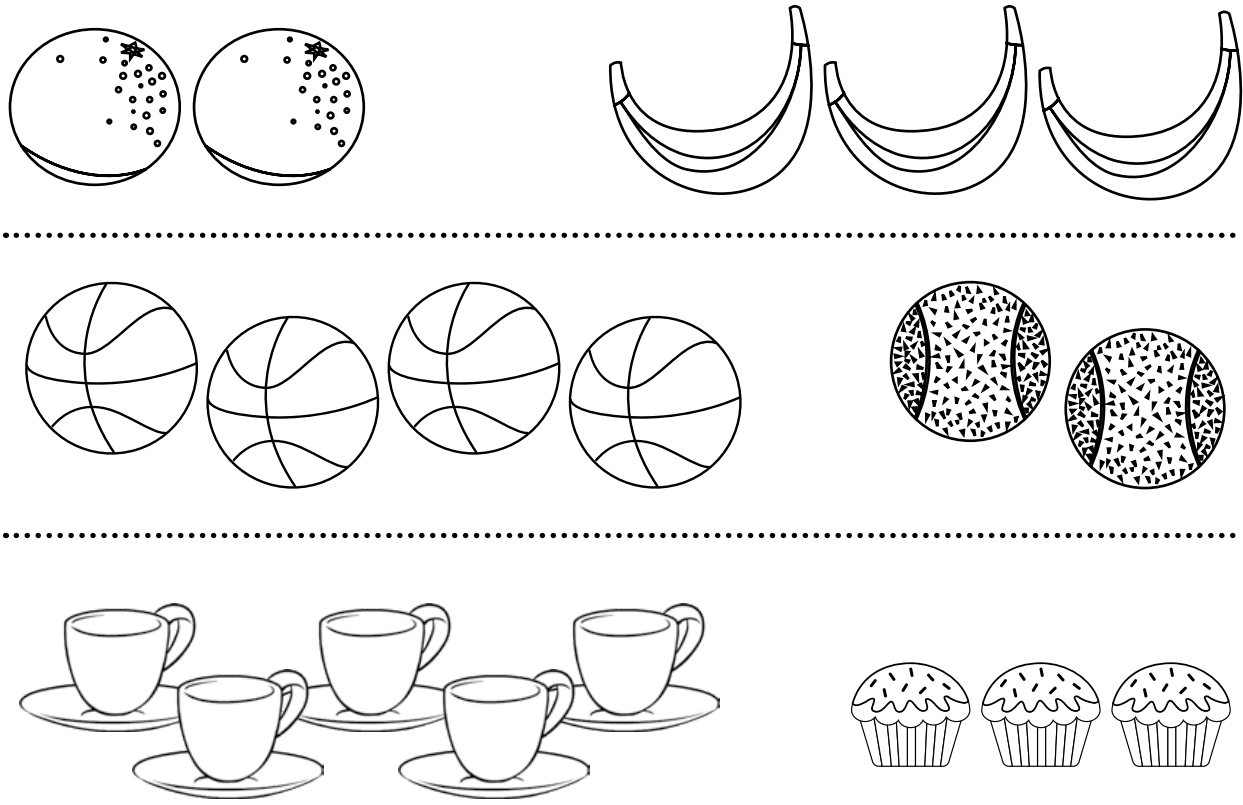

Color the group that has **more** in each row.

2

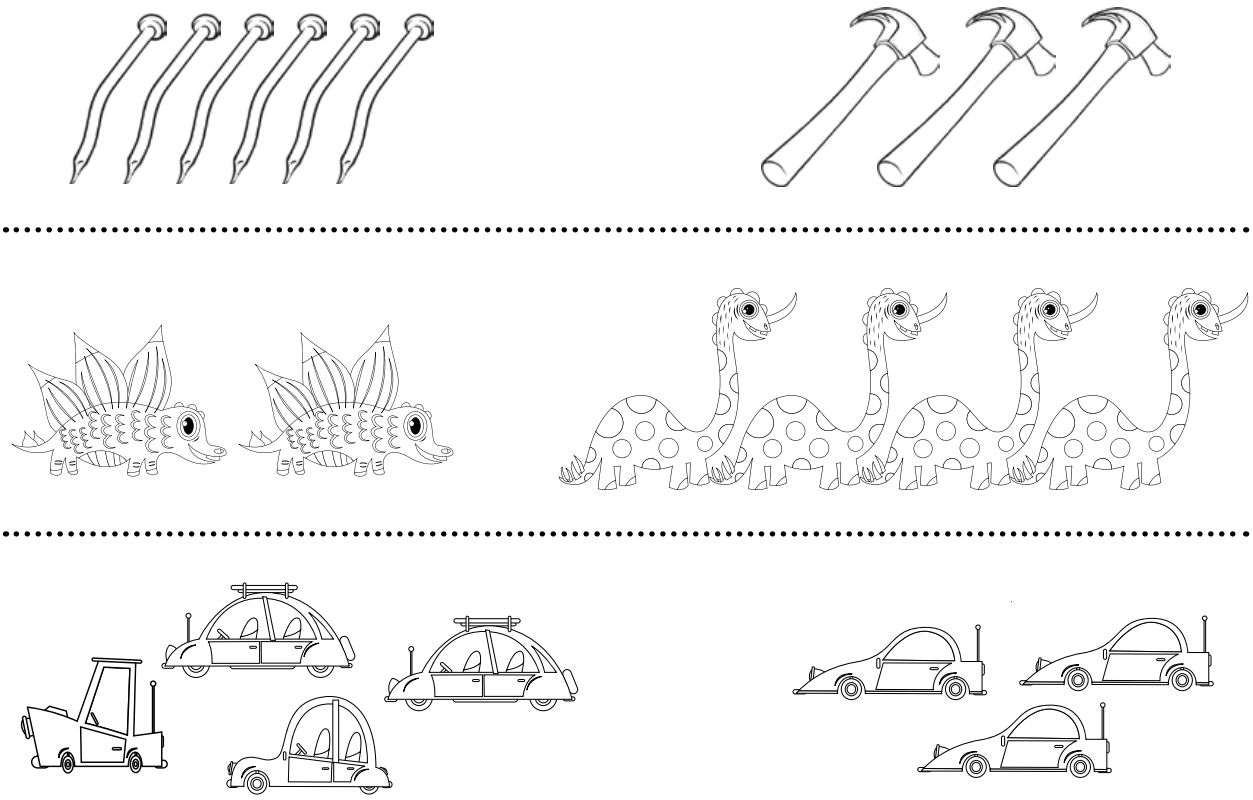

Circle the group that has **less** in each row.

Mathseeds © Blake eLearning

1

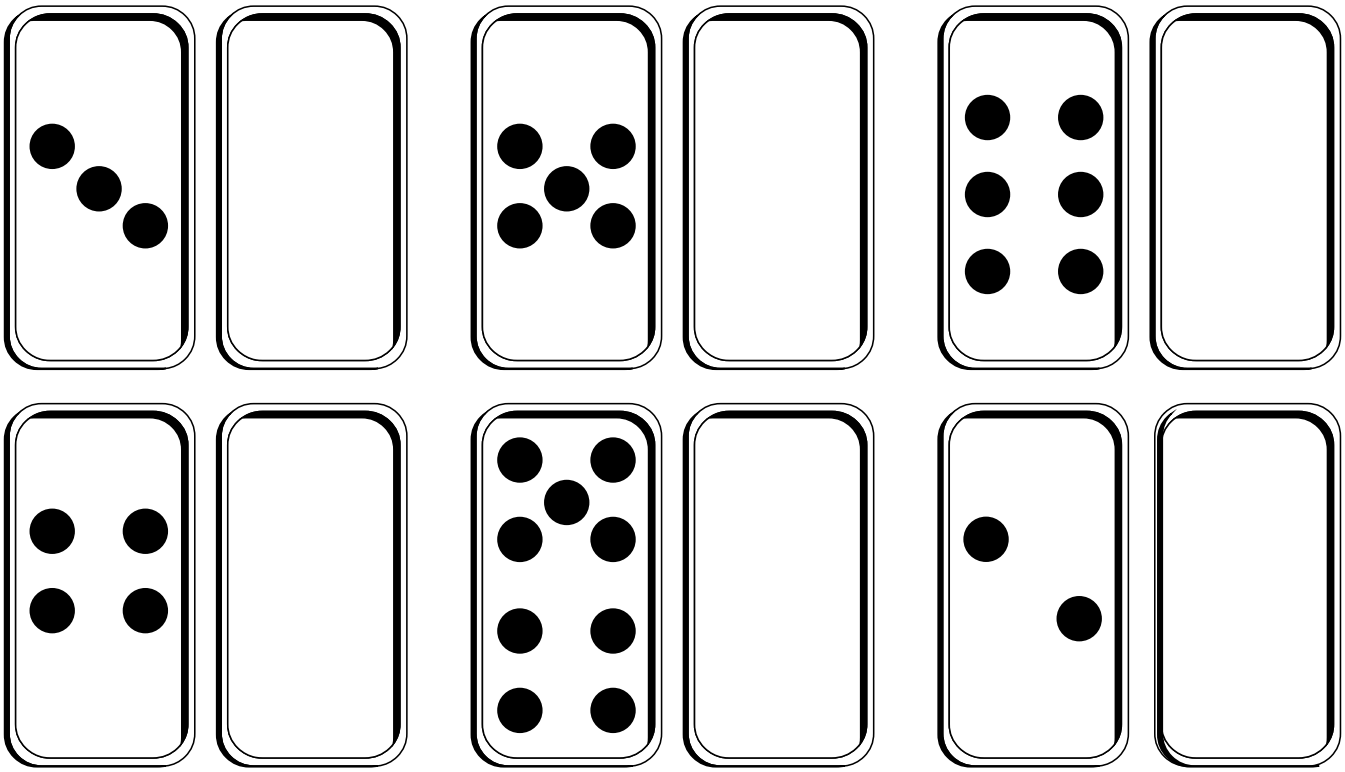

Draw the same number of dots.

2

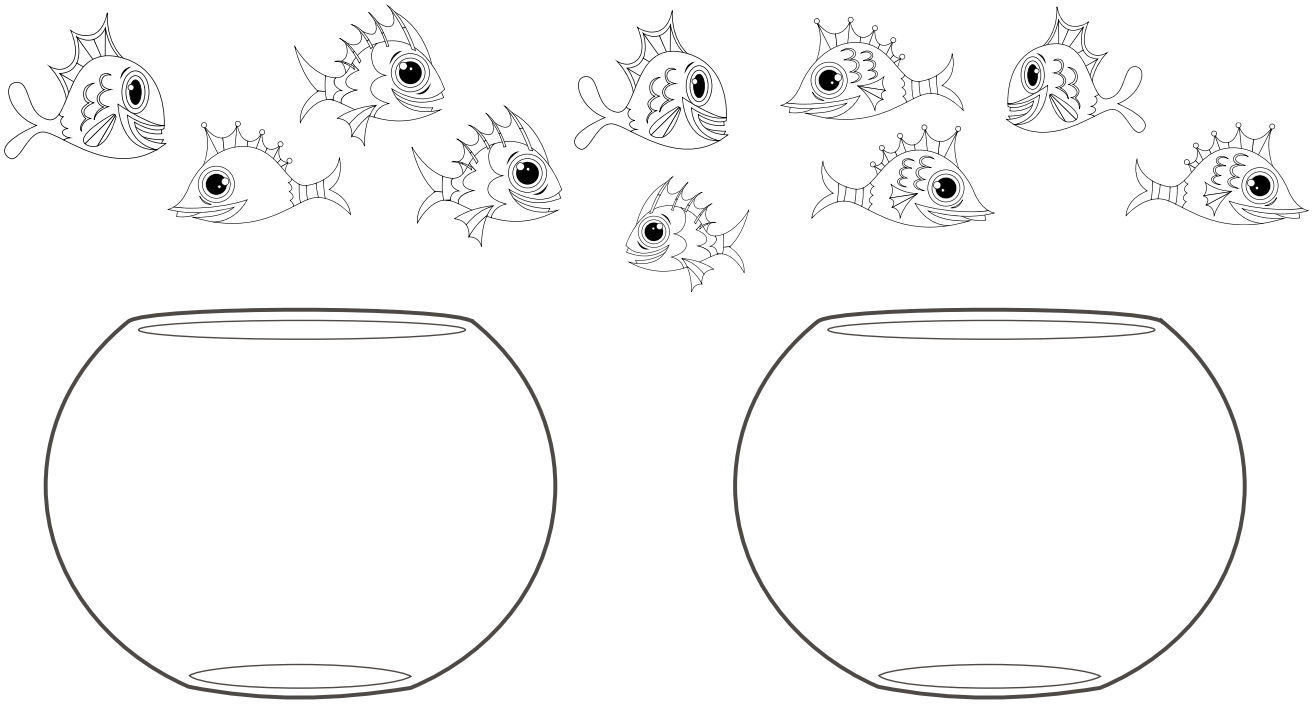

Put the same number of fish in each bowl.

How many fish? ☐ How many fish? ☐

Mathseeds © Blake eLearning

CURVED AND STRAIGHT

1

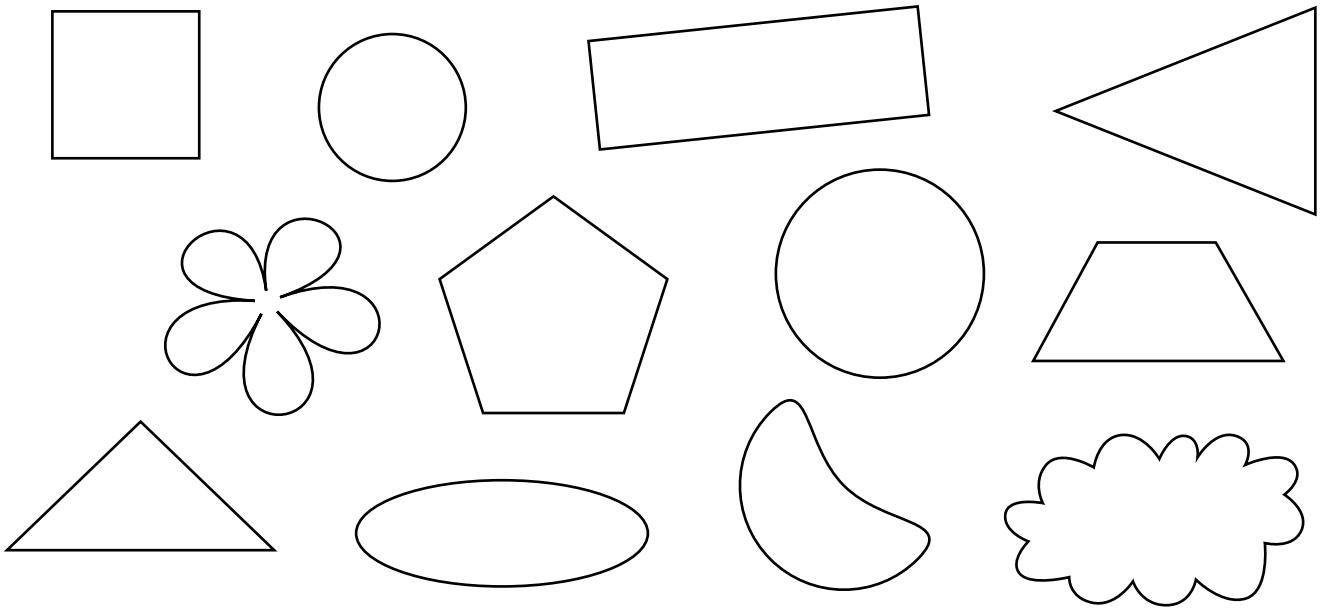

Color the shapes with straight sides pink, curved sides green.

2 Draw a shape

with straight lines.	with curved lines.

3 Trace.

curved straight

Mathseeds © Blake eLearning

SHAPE SIDES

1 Complete. ✓ = yes ✗ = no

rectangle	triangle	circle	square

shape	name	straight sides?	curved sides?
□	square	✓	✗
○			
▭			
△			

2 Draw a shape with 3 straight sides and 1 curved side.

Mathseeds © Blake eLearning

COUNT TO ADD

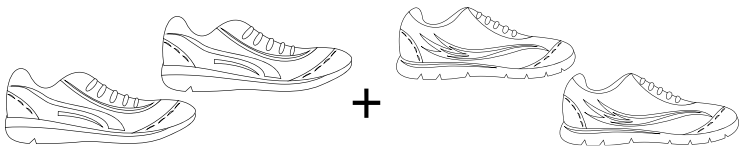

Count and add.

+ =

☐ and ☐ makes ☐

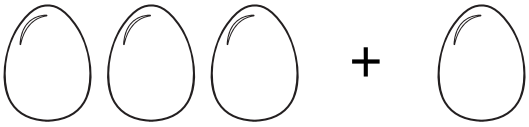

+ =

☐ and ☐ makes ☐

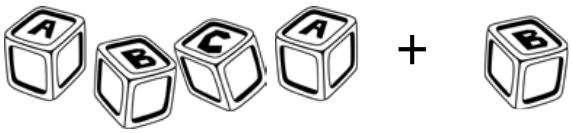

+ =

☐ and ☐ makes ☐

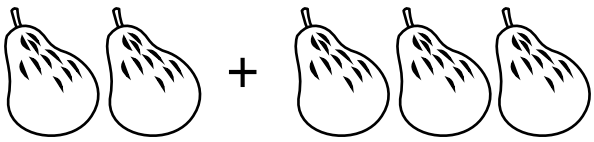

+ =

☐ and ☐ makes ☐

Mathseeds © Blake eLearning

DRAW AND ADD

1 Draw, count, and find the total.

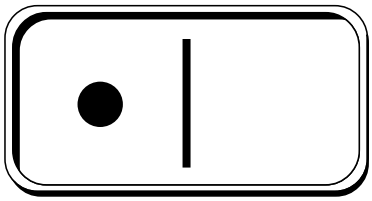

1 + 4 = ☐

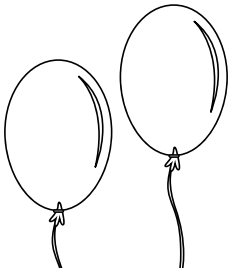

2 + 2 = ☐

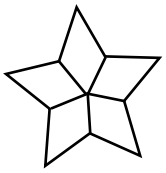

1 + 1 = ☐

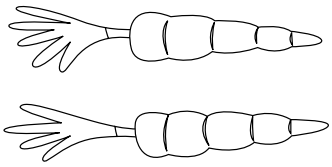

2 + 1 = ☐

2 Draw two groups to make the total.

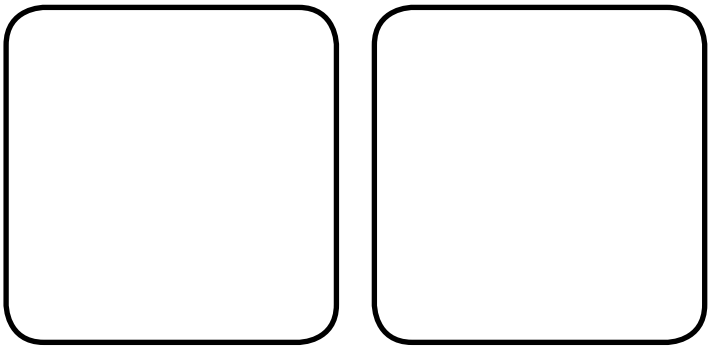

☐ + ☐ = 5

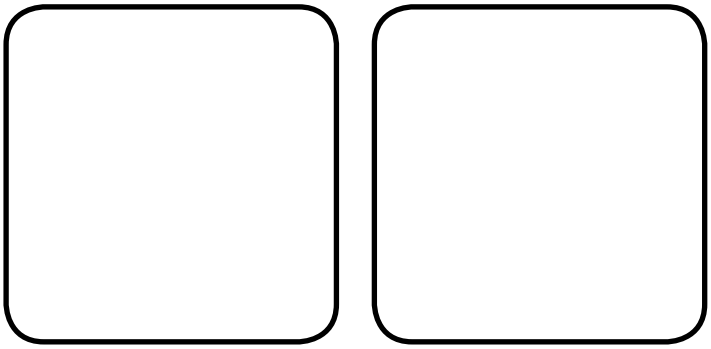

☐ + ☐ = 4

Mathseeds © Blake eLearning

PICK A NUMBER

1 Pick a number between 6 and 10. Write it. ☐

2 Is this your number? Circle yes or no.

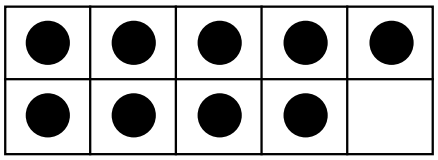

yes no

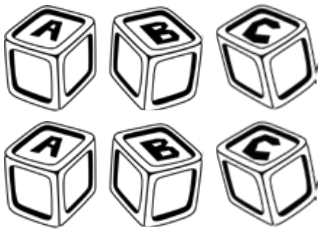

yes no

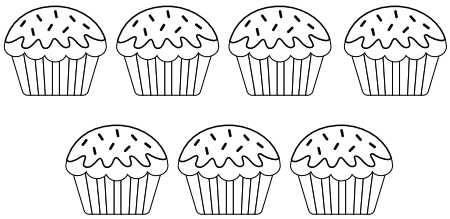

yes no

3 Draw your number in 3 ways.

4 Write your number word.

_____

5 Circle your number.

0 1 2 3 4 5 6 7 8 9 10

Mathseeds © Blake eLearning

DOC'S SHAPES

1

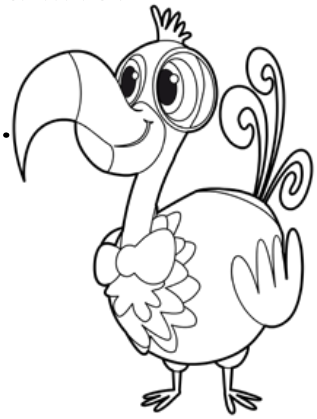

Doc has a box with lots of circles and lots of squares.

He picks out 3 shapes and puts them down in a line.

What 3 shapes could they be?

Read.

2 Underline the question.

3 Circle the shapes and numbers.

4 Make patterns. Draw the pictures.

5 I found _____ different ways to solve the problem.

Mathseeds © Blake eLearning

WORD PROBLEMS 1

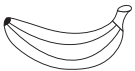

1

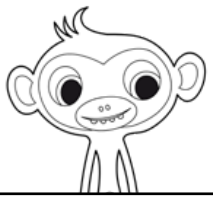

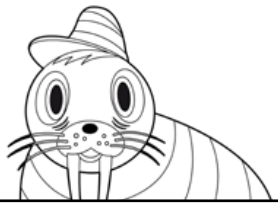

Mango has 3 bananas. Waldo has 2 bananas.

Draw.

How many 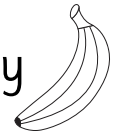 altogether?

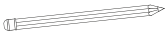

2

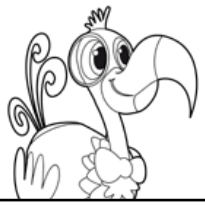

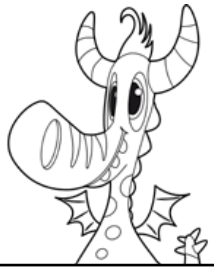

Doc has 2 pencils. Dizzy has 1 pencil.

Draw.

How many 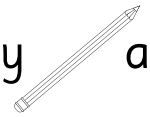 altogether?

Mathseeds © Blake eLearning

PITSTOP ADDITION

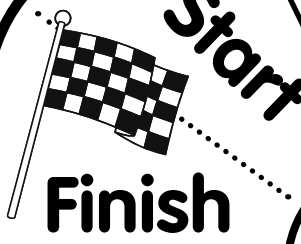

You will need a die, counters, and a partner.

2 + 2 =

4 + 0 =

3 + 2 =

1 + 3 =

1 + 4 =

3 + 0 =

5 + 0 =

1 + 1 =

3 + 1 =

2 + 1 =

1 + 2 =

1 + 0 =

4 + 1 =

2 + 3 =

2 + 0 =

HOW TO PLAY

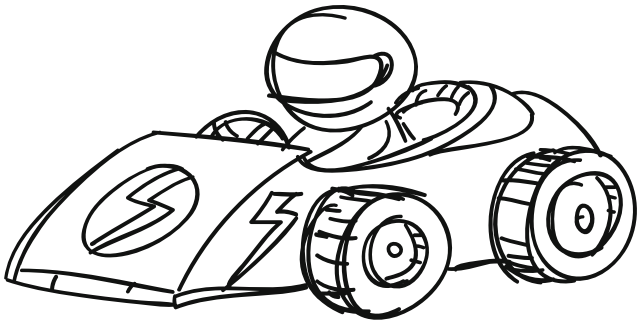

1. Both players put their markers on the 'Start'.
2. Take it in turns.
3. Each player solves the addition sum on the 'pitstop' they land on.
4. Check other's answers. Move back one place if you get it wrong.
5. The winner is the first to reach the 'Finish' line.

Mathseeds © Blake eLearning

Get Ready for Grade 1

Number Lines
Online lesson: Lesson 25 – Number Lines 1-10
Worksheets: Number Line Match, Number Line Work

Length
Online lesson: Lesson 26 – Long and Short
Worksheets: Length Words, Match and Draw

Patterns
Online lesson: Lesson 27 – Patterns
Worksheets: Continue Patterns, Complete Patterns

Number Lines 2
Online lesson: Lesson 28 – Number lines 2
Worksheets: Count Forward and Back, Before and After

Weight
Online lesson: Lesson 29 – Heavy and Light
Worksheets: Weight Words, Compare Weights

Bonus

Poster: Measurement
Online: Driving Tests Early Number 9, Early Measurement 1-12, Early Patterns 1-3
Sheets: Scavenger Hunt, Bead Necklaces, Hefting
Game: Tall Towers

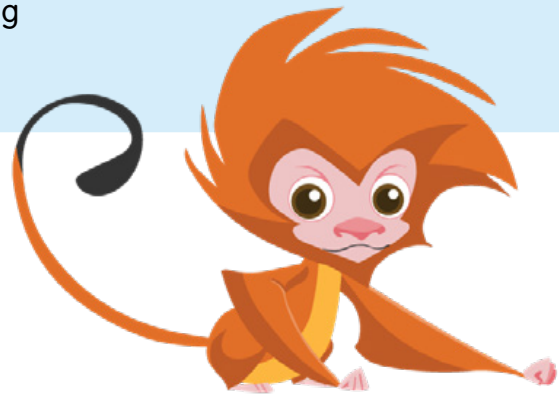

Mathseeds © Blake eLearning

Poster

Measurement

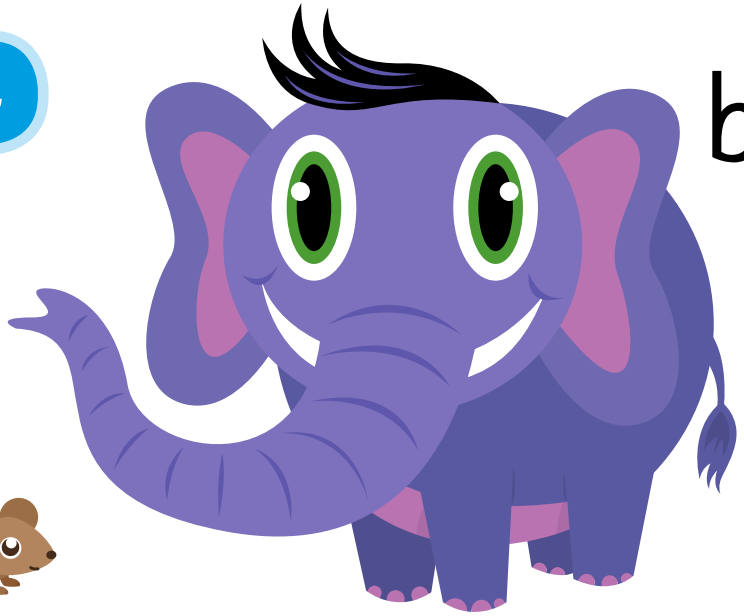

big

small

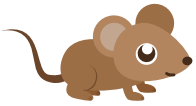

tall

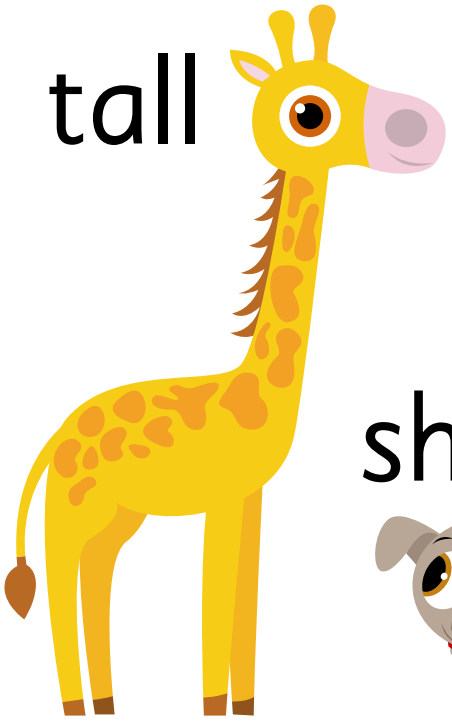

short

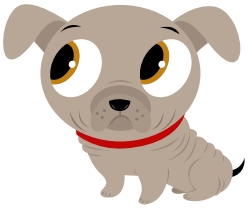

light

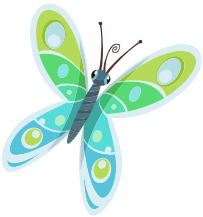

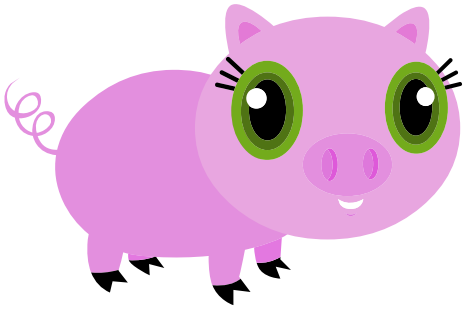

heavy

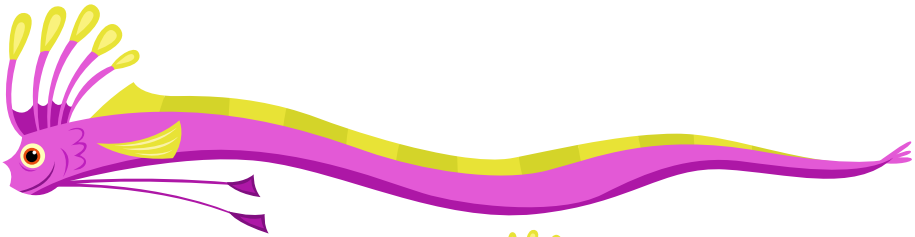

long

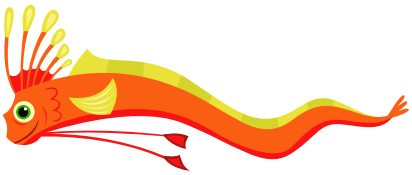

short

Mathseeds © Blake eLearning

NUMBER LINE MATCH

1

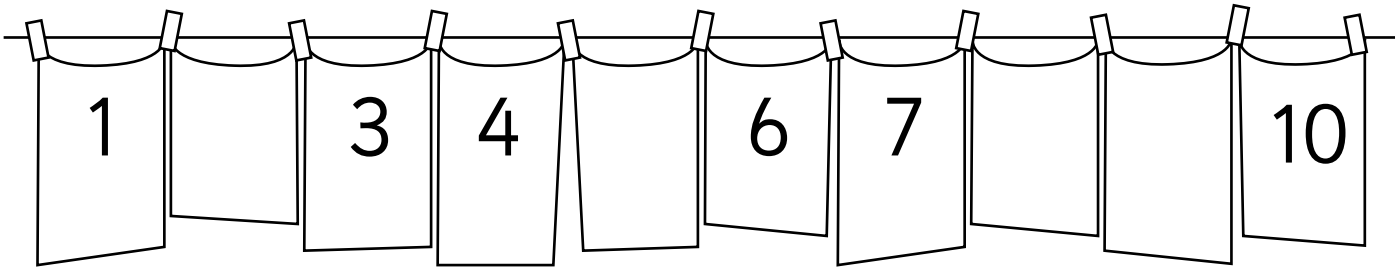

Complete the number line.

2

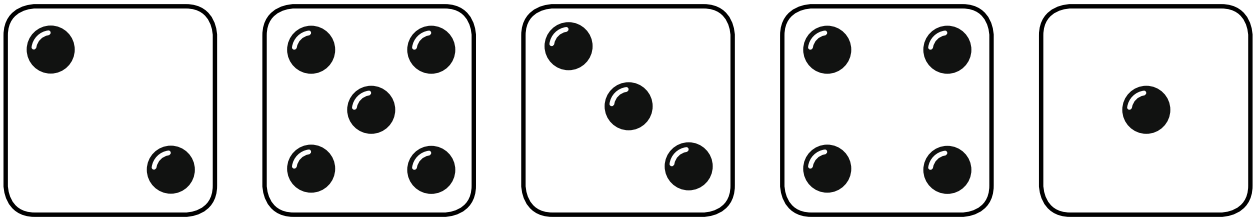

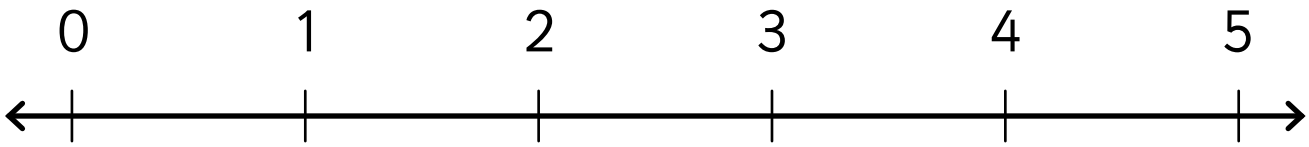

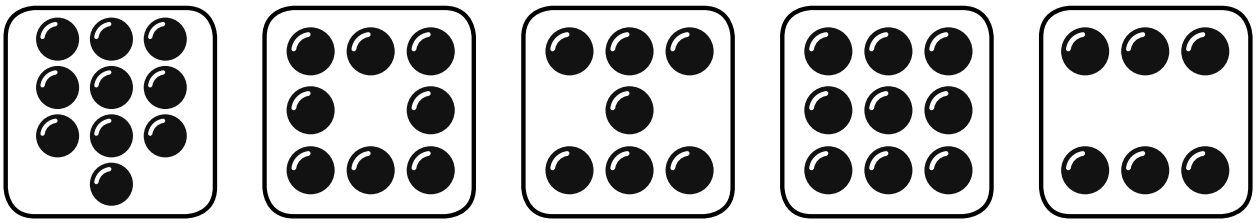

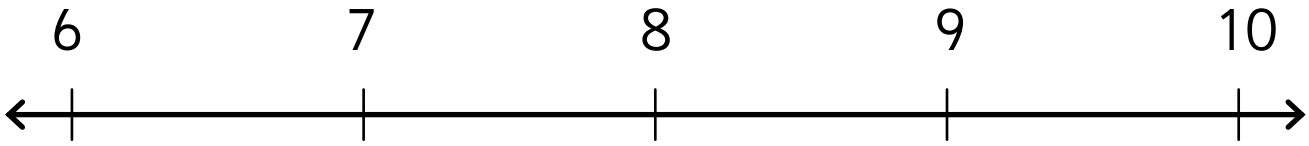

Count the dots. Join to the number line.

Mathseeds © Blake eLearning

1

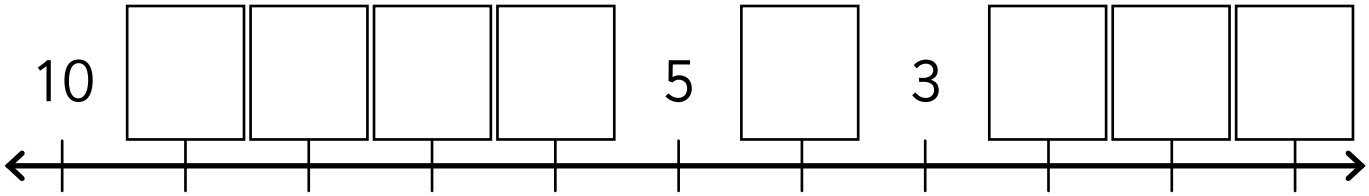

Complete the number line.

2 Join the pieces together.

5	6	7
1	2	3
3	4	5

6	7	8
8	9	10
4	5	6

3

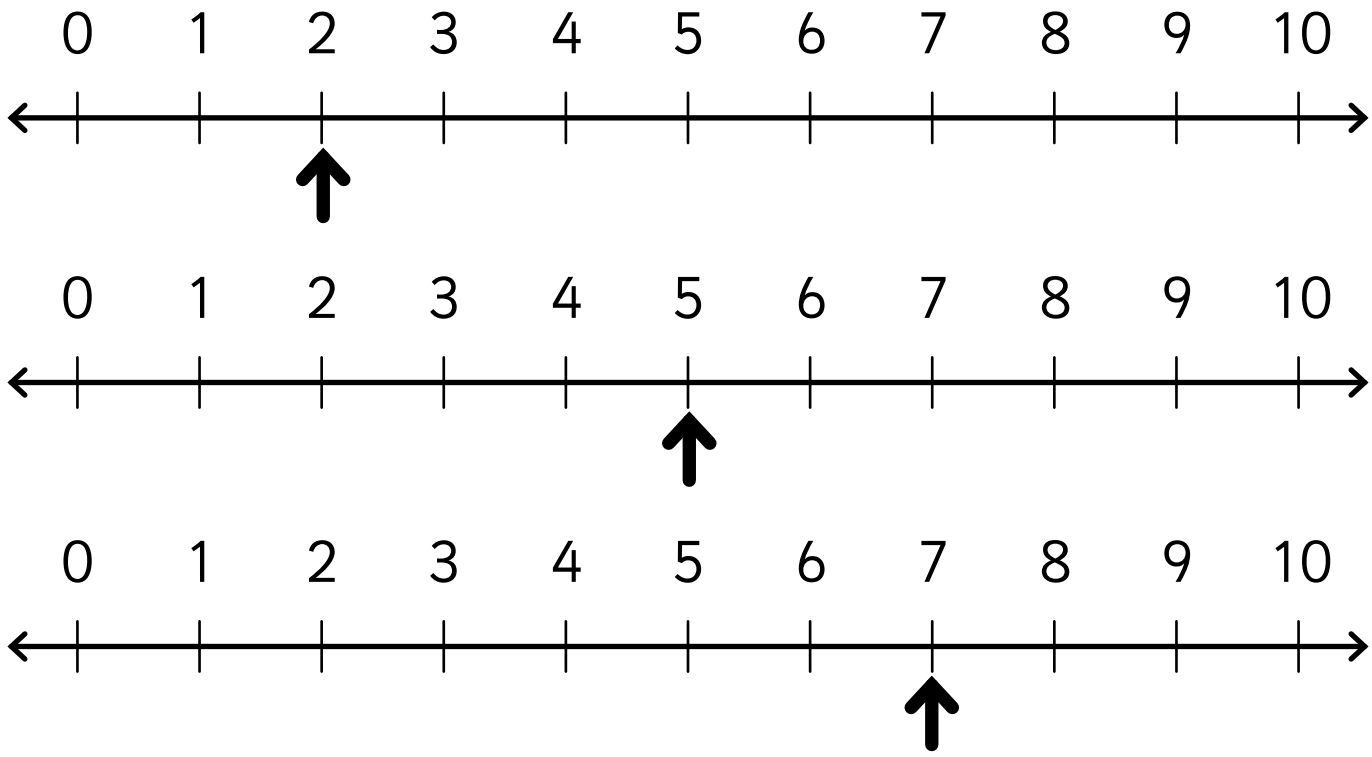

Count forward 3 places. Circle the number.

Mathseeds © Blake eLearning

1 Trace and write.

short

long

2

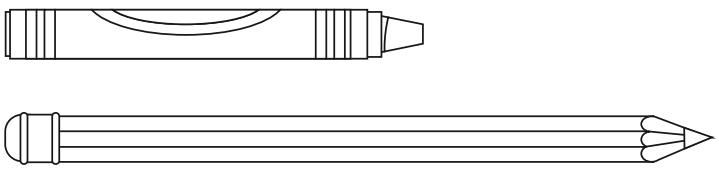

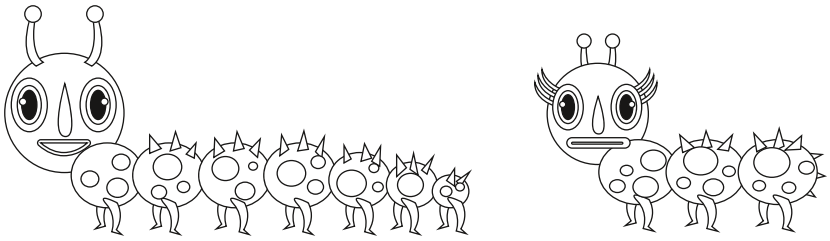

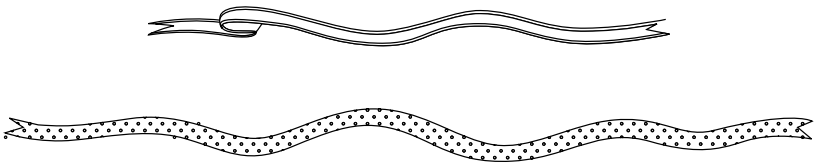

Match each picture to a word.

longer

shorter

longer

shorter

longer

shorter

Mathseeds © Blake eLearning

1

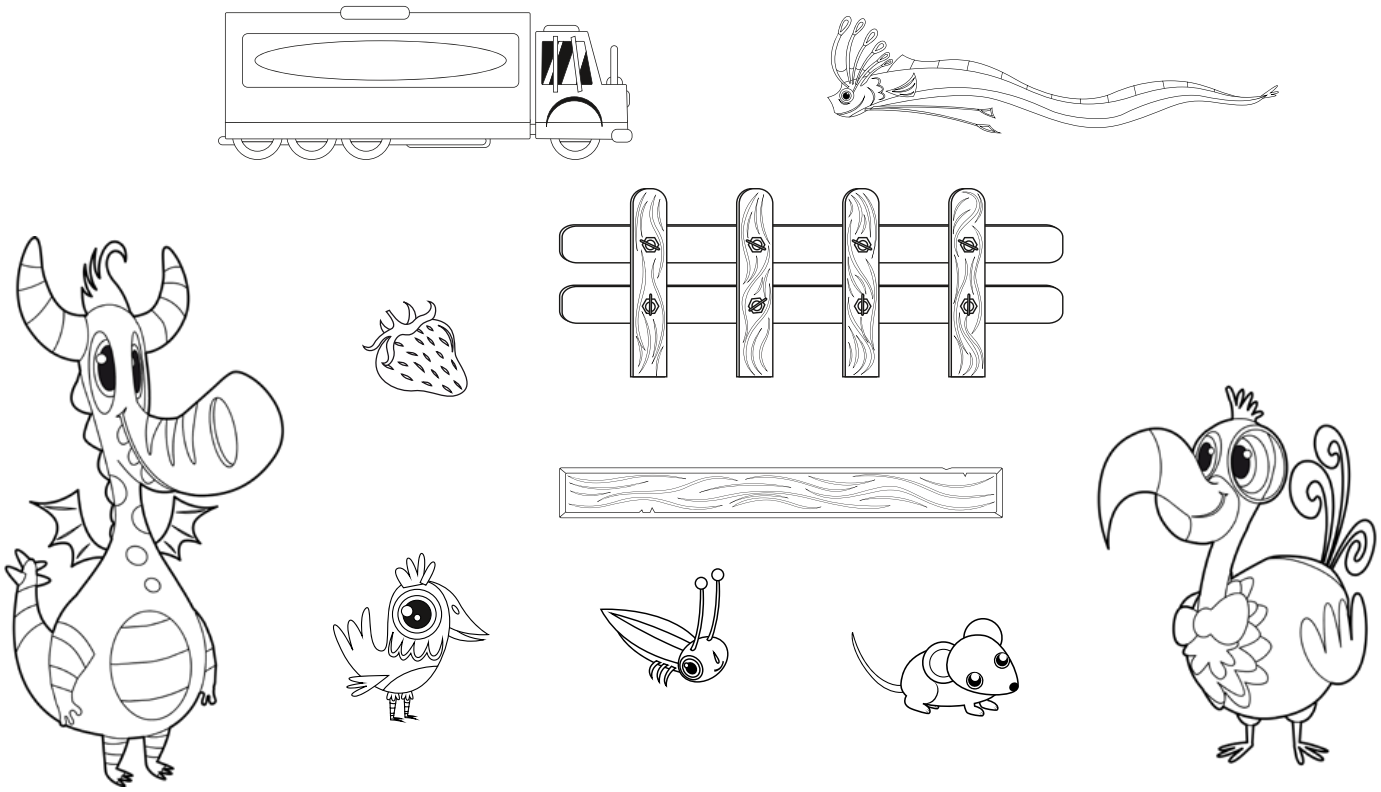

Join **long** things to Dizzy and **short** things to Doc.

2 Draw.

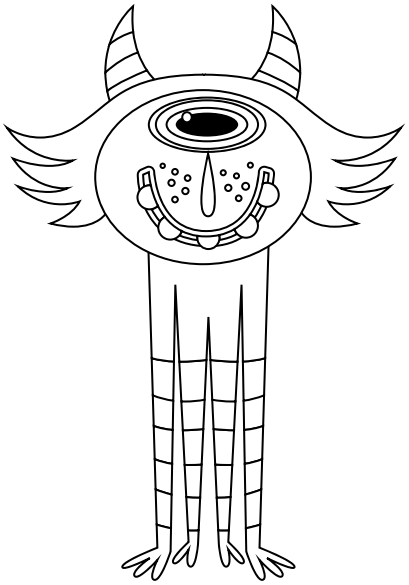

a shorter monster

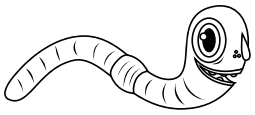

a longer worm

Mathseeds © Blake eLearning

CONTINUE PATTERNS

1 Draw the next three shapes in each row.

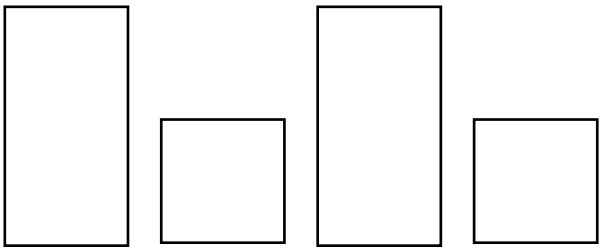

_____ _____ _____

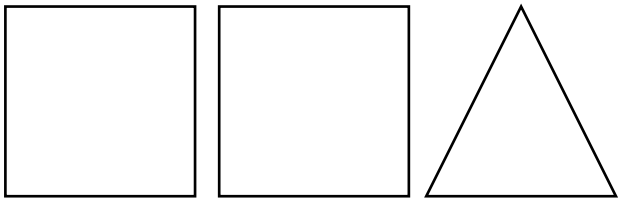

_____ _____ _____

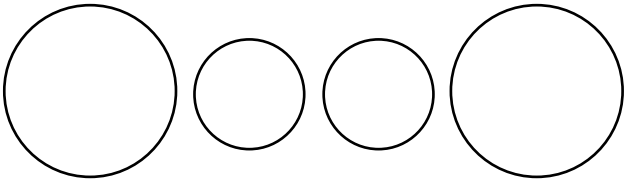

_____ _____ _____

2 Draw the next three things in each pattern.

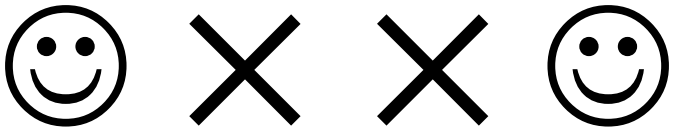

_____ _____ _____

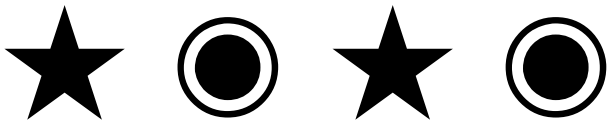

_____ _____ _____

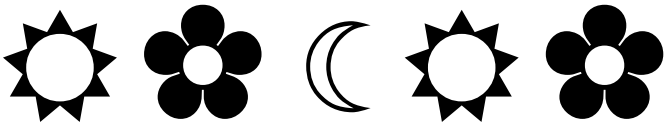

_____ _____ _____

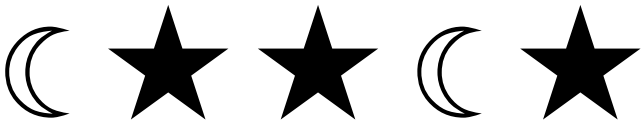

_____ _____ _____

Mathseeds © Blake eLearning

COMPLETE PATTERNS

1

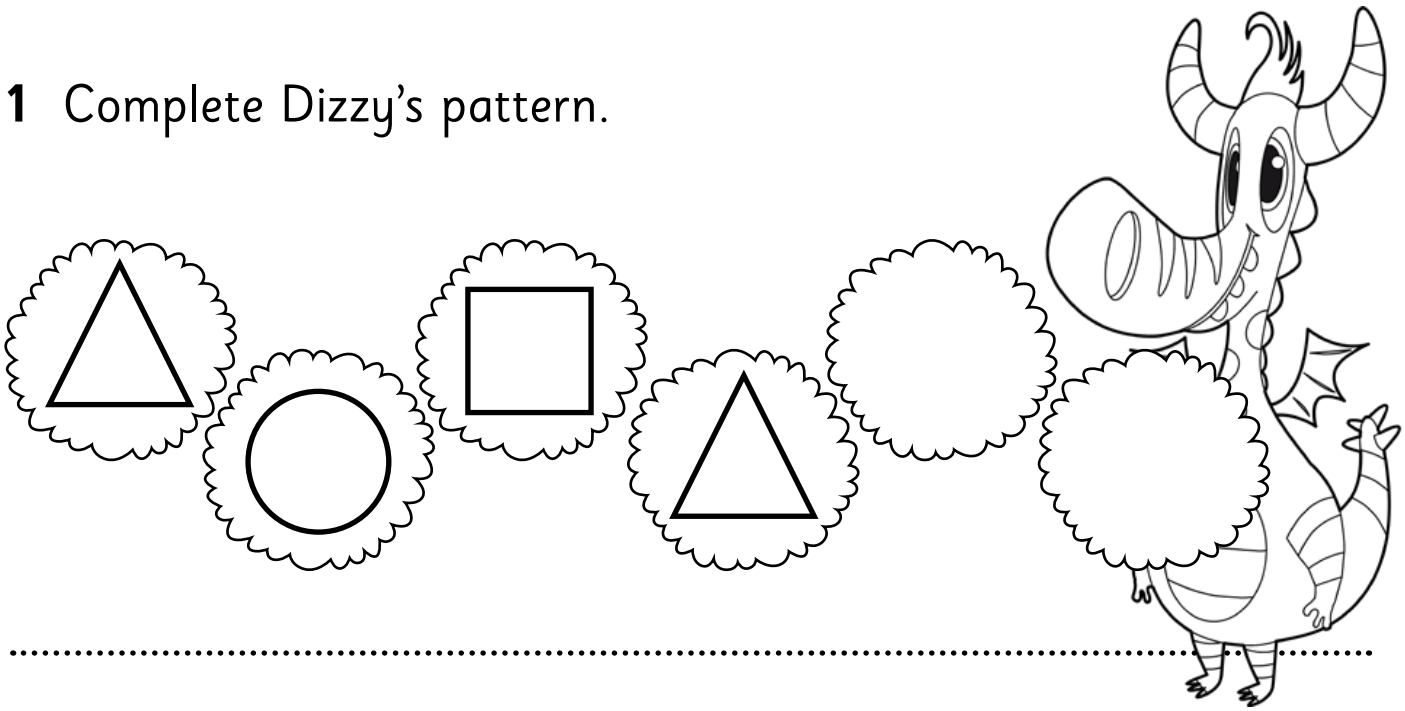

Complete Dizzy's pattern.

2

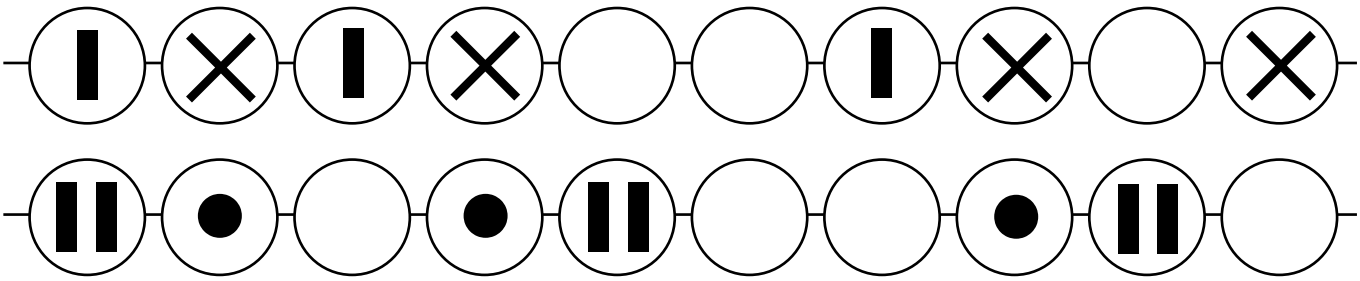

Draw in the missing beads.

3

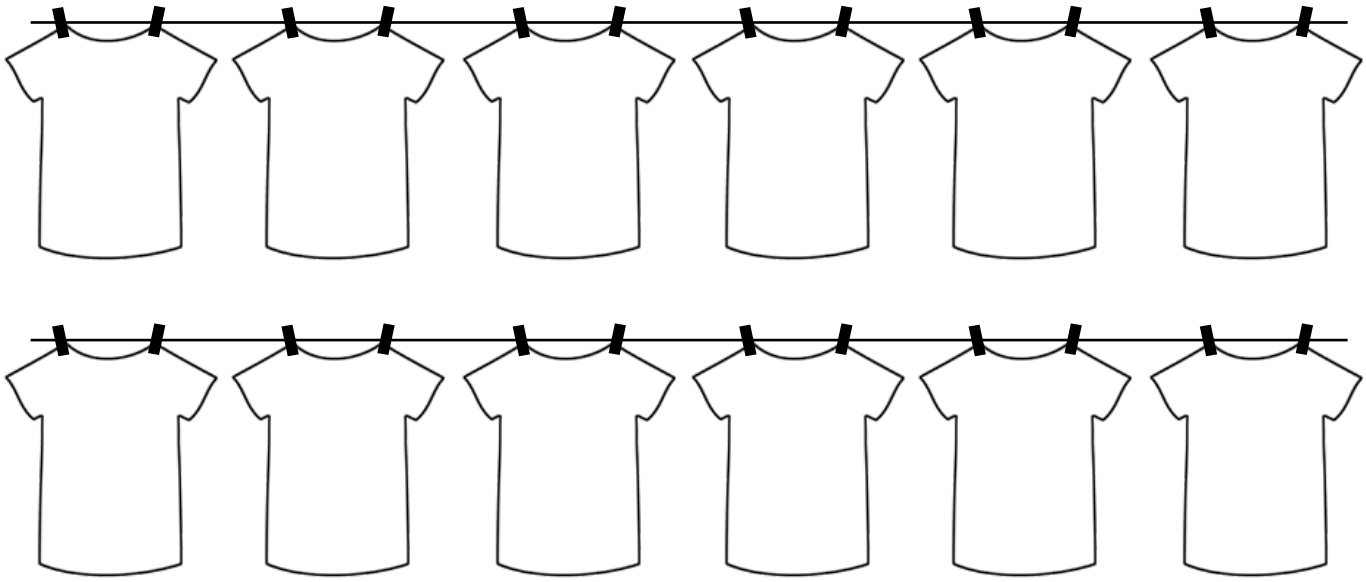

Color these shirts to make a pattern.

Mathseeds © Blake eLearning

COUNT FORWARD AND BACK

1

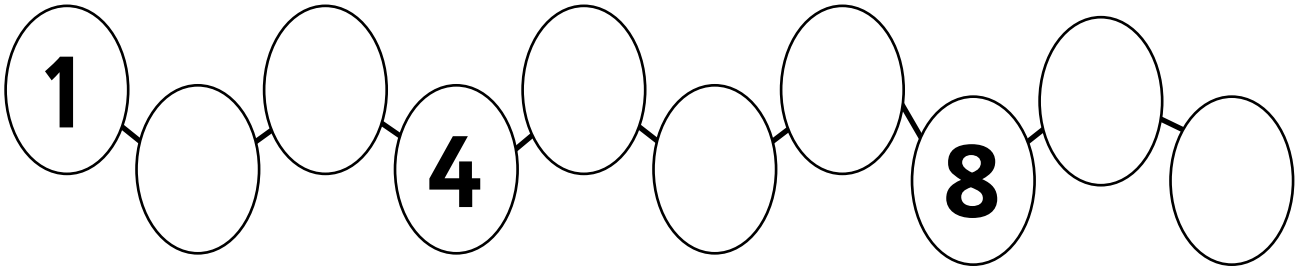

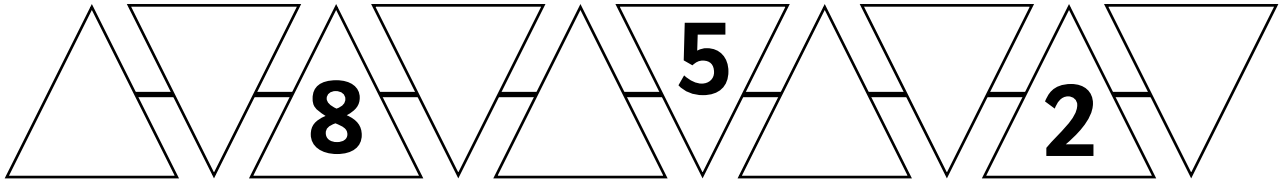

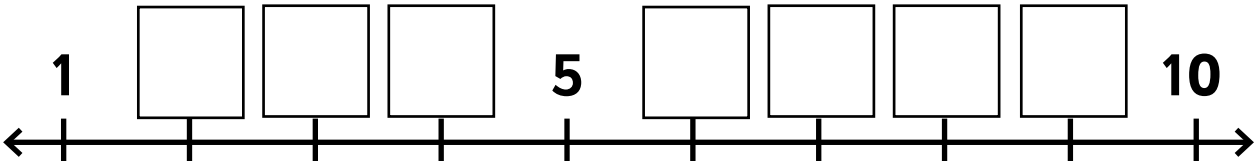

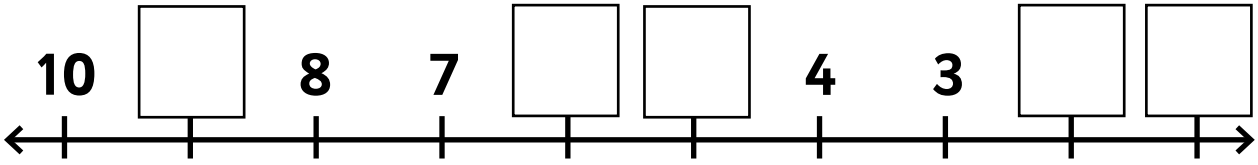

Complete each number line.

2

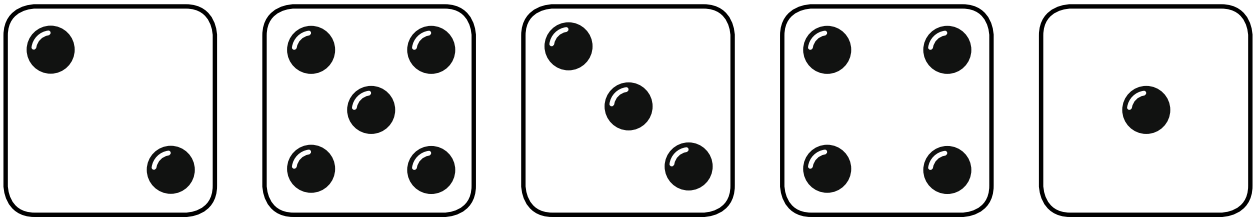

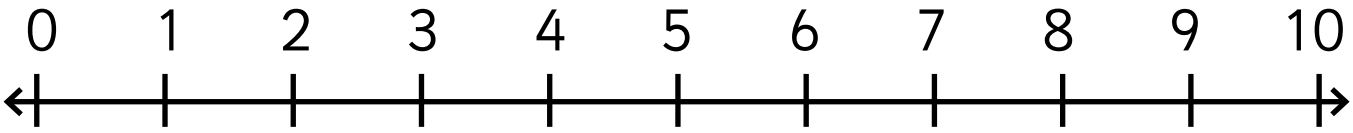

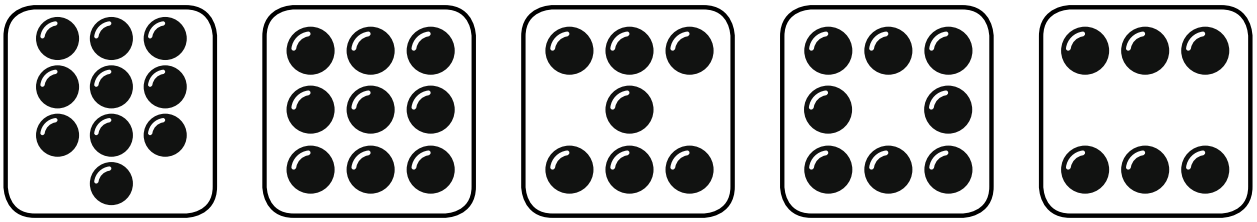

Join each dot pattern to its number.

Mathseeds © Blake eLearning

BEFORE AND AFTER

1

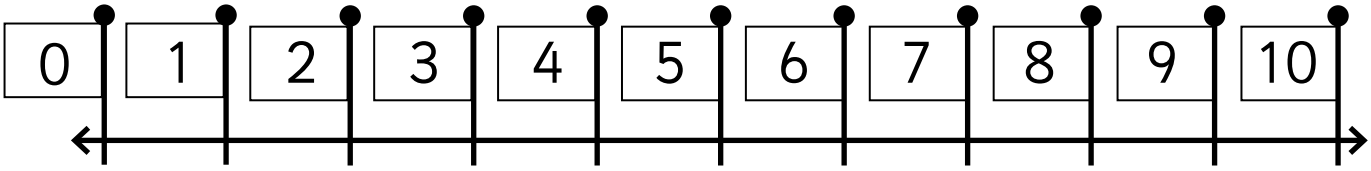

Color the number.

before 3.

after 7.

2

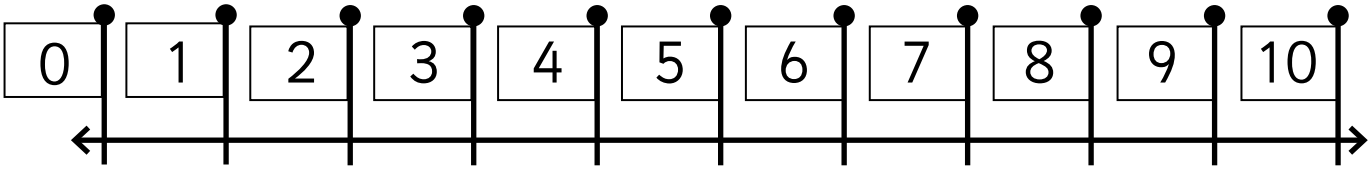

before 7.

after 9.

3

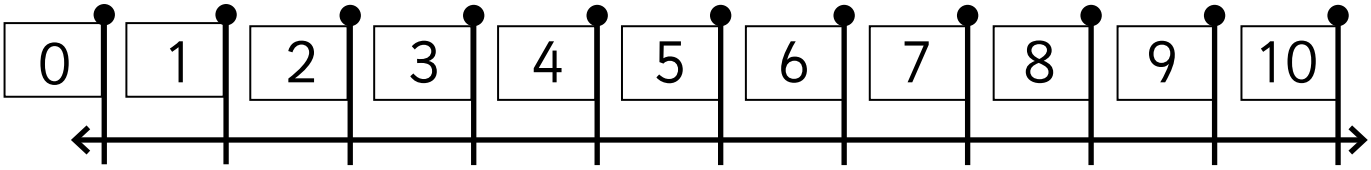

before 10.

after 2.

4

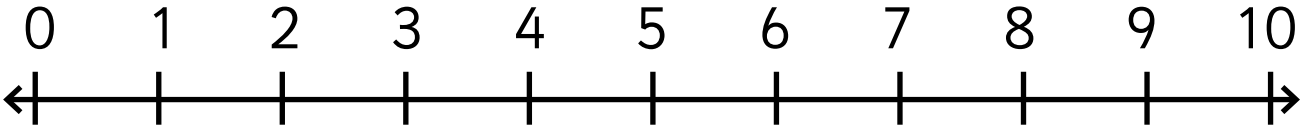

Circle the number.

before 5.

after 9

5

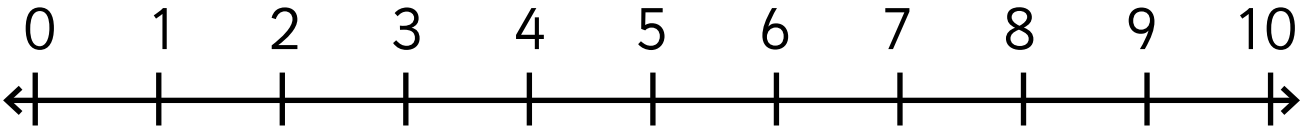

before 9.

after 4

Mathseeds © Blake eLearning

1 Match each picture to a word.

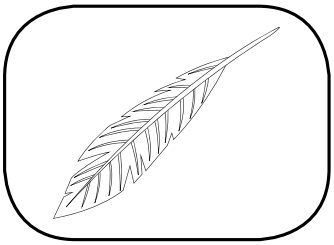

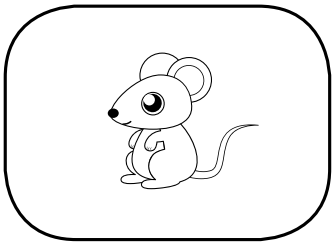

heavy

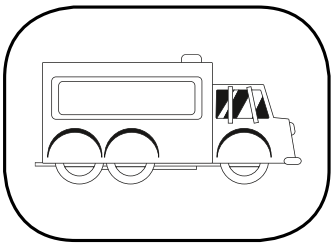

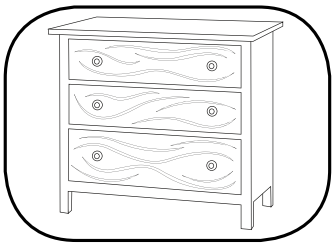

light

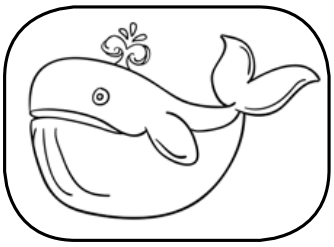

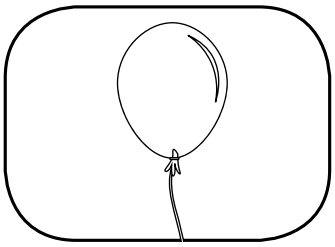

2

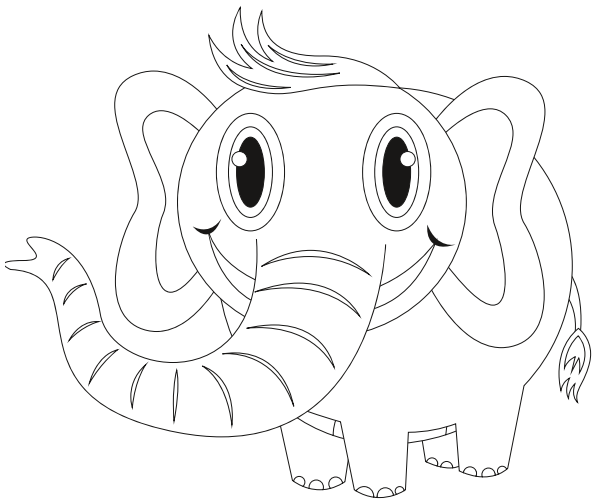

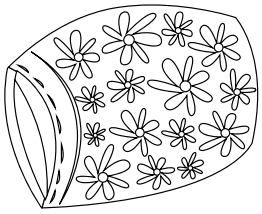

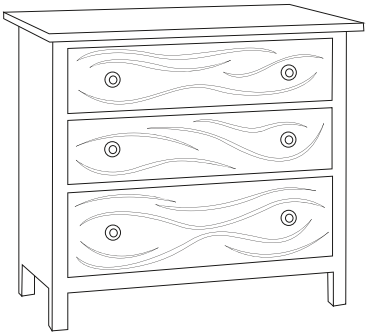

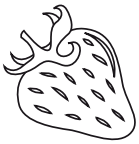

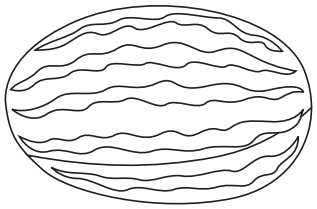

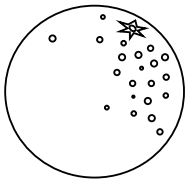

Match each picture to a word.

lightest

heavier

heaviest

Mathseeds © Blake eLearning

1 Draw.

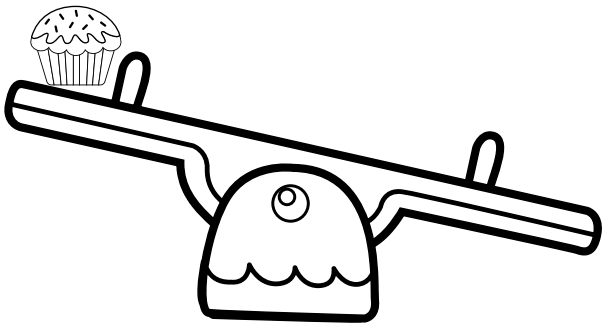

a heavier thing

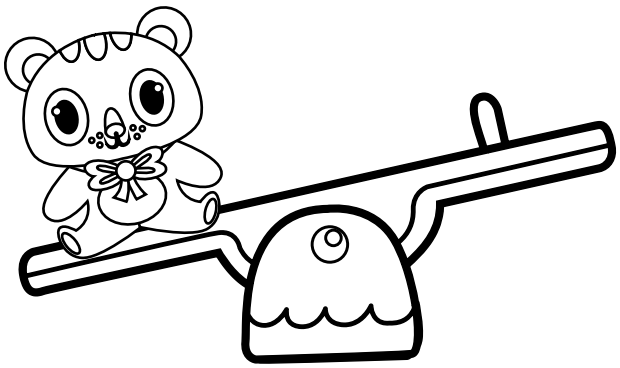

a lighter thing

2

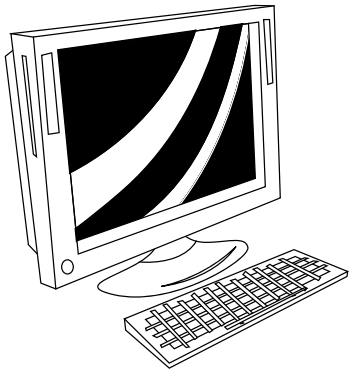

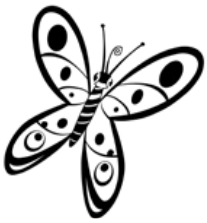

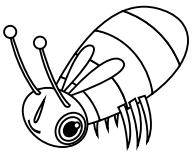

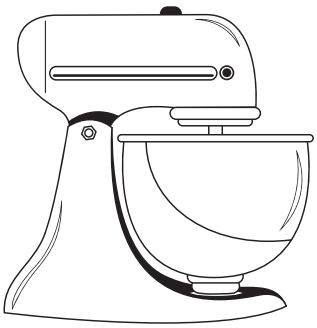

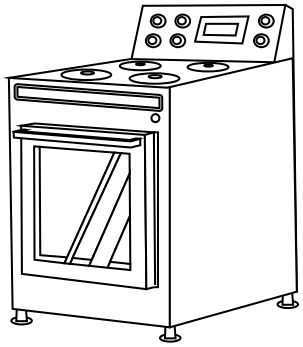

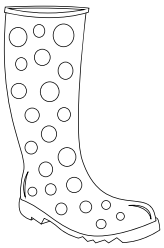

Circle the **heavier** thing in each pair.
Color the **lighter** thing.

Mathseeds © Blake eLearning

SCAVENGER HUNT

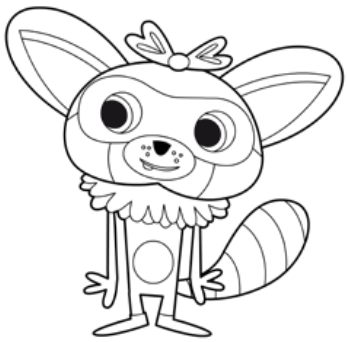

Find 3 things that are taller than you.

Find 3 things that are shorter than you.

Complete. Draw or write.

taller	shorter

Mathseeds © Blake eLearning

1

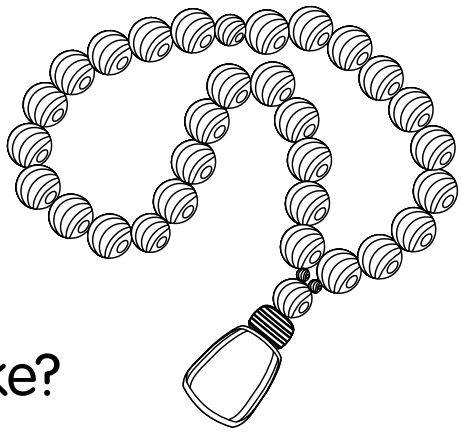

Read.

Ruby is making a bead necklace. Some beads are red, some are green, and some are yellow.

What could Ruby's necklace look like?

2 Underline the question. **3** Circle the facts.

4

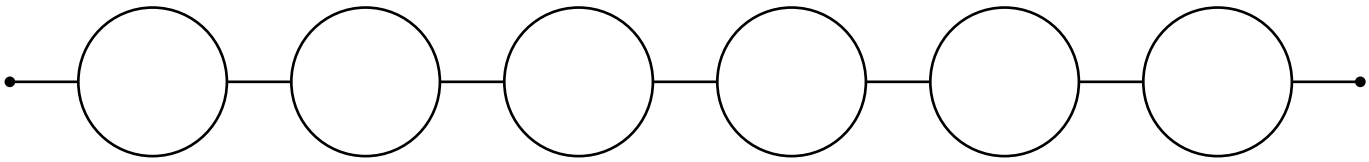

Make patterns. Color the beads.

5

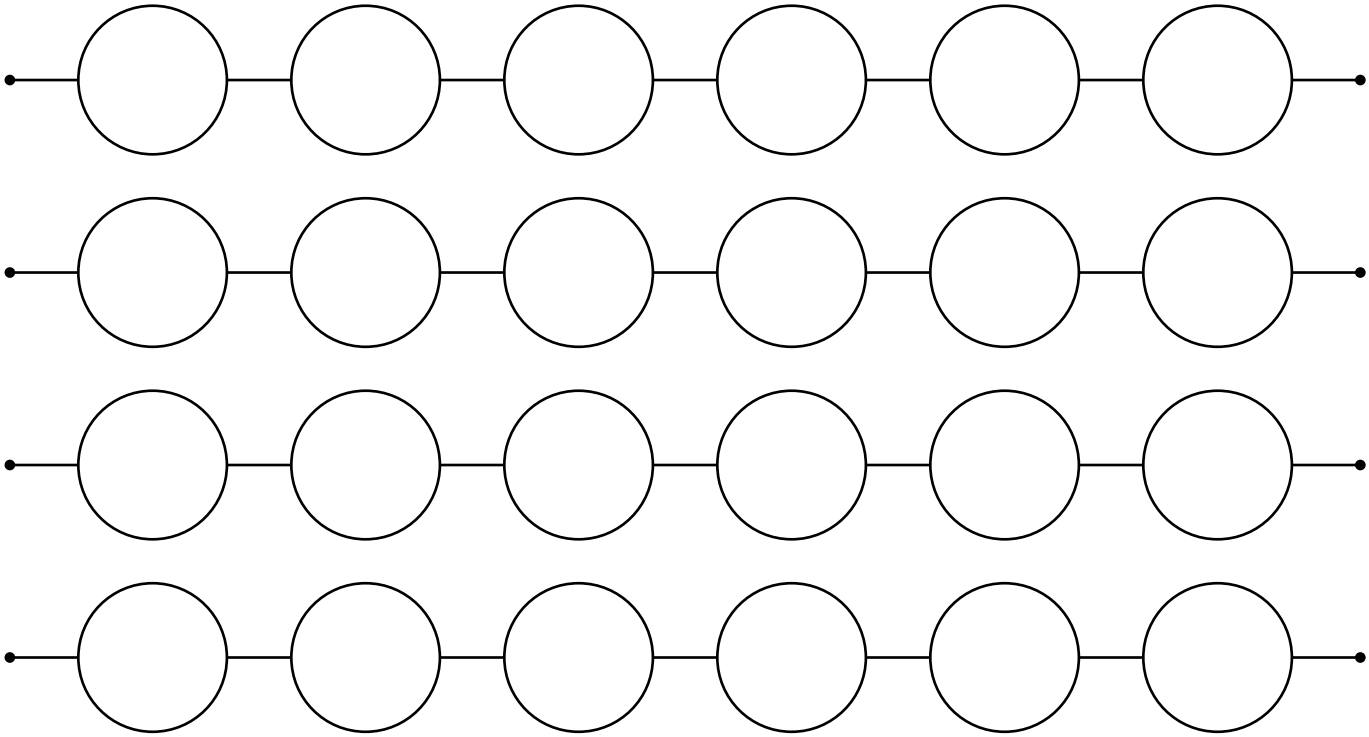

Draw some different ways to solve this problem.

6 I found _____ different ways to solve the problem.

Mathseeds © Blake eLearning

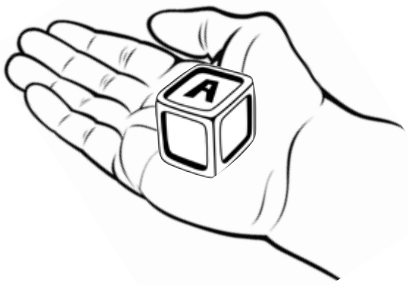

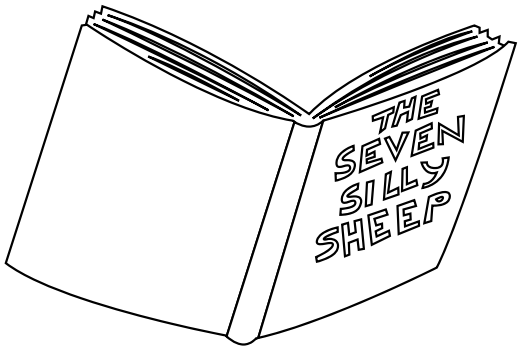

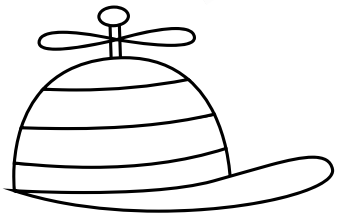

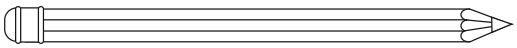

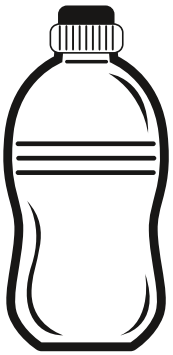

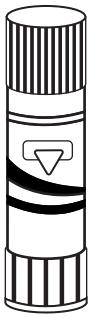

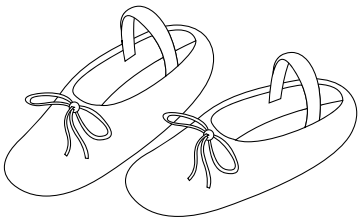

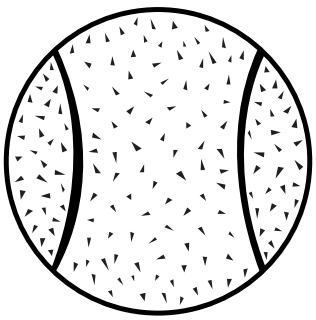

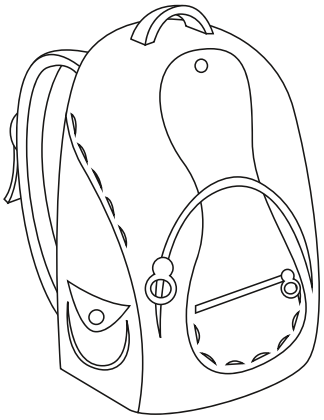

Hold each pair of things in your hands.
Can you feel which one is heavier?
Color the heavier object in each pair.

Mathseeds © Blake eLearning

You will need cubes, dice, and a partner ☺.

1

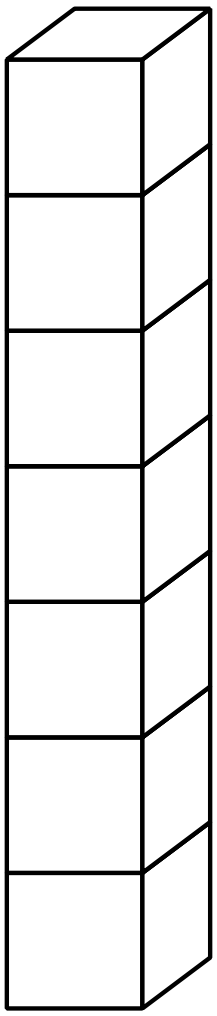

Roll the dice and pick up the same number of cubes.

2

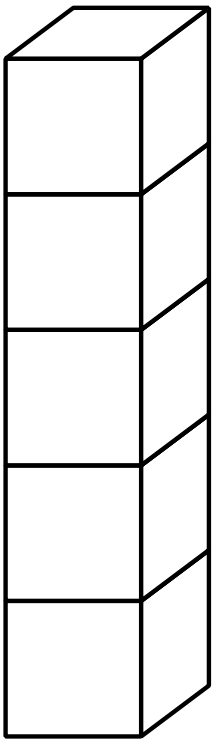

After 3 turns stack your cubes into a tower.
The tallest tower wins. Play 2 more games.

OR

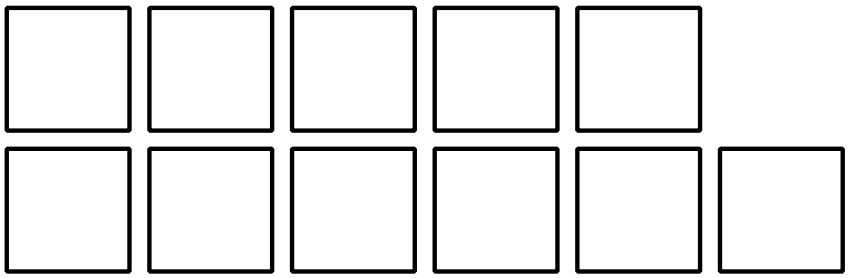

You can make a line of cubes and compare lengths.

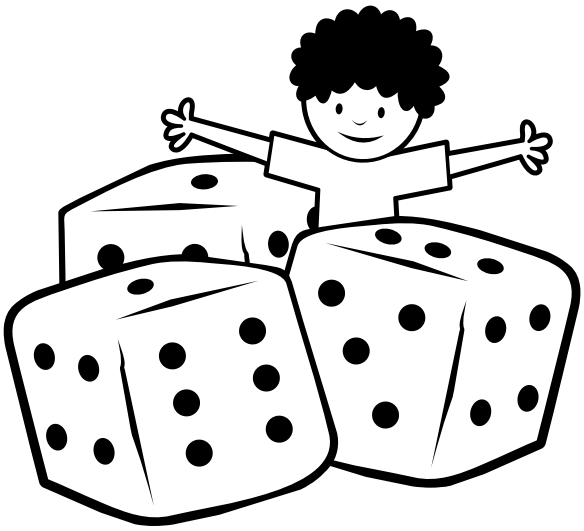

The longest tower wins. Play 2 more games.

	Winner
Game 1	
Game 2	
Game 3	

Mathseeds © Blake eLearning